Core Knowledge® MATHEMATICS

Flat Shapes All Around Us

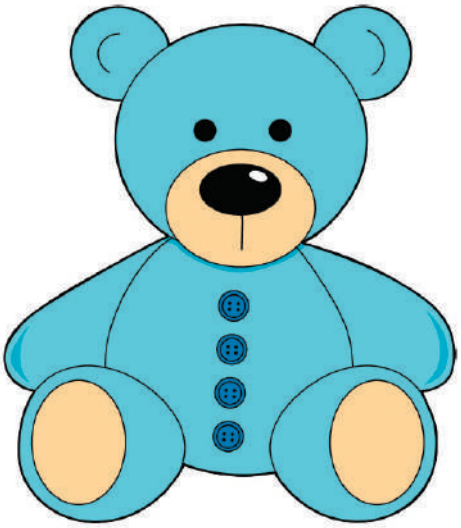

Student Workbook

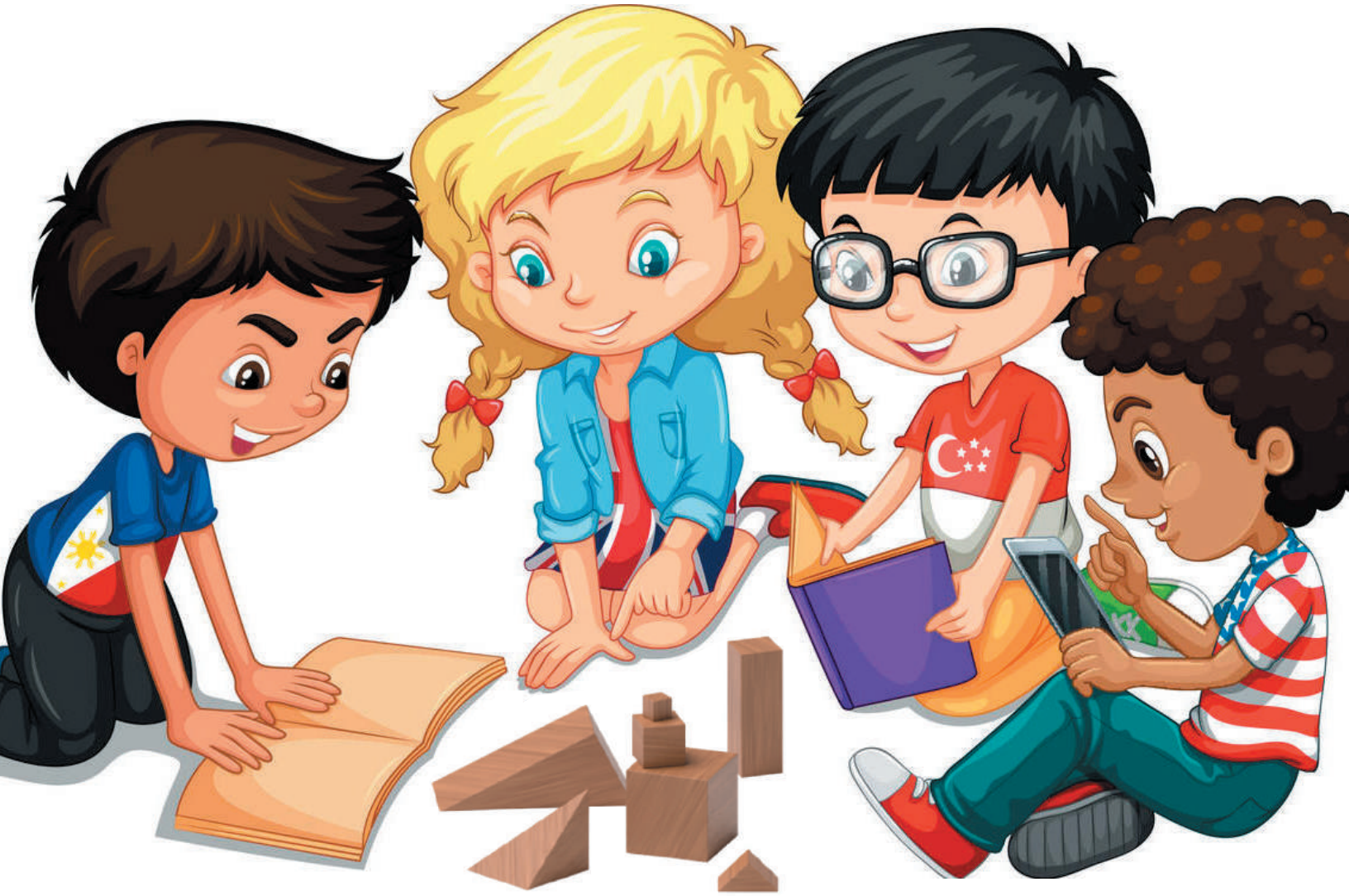

Creative Commons Licensing

This work is licensed under a
Creative Commons Attribution-NonCommercial-ShareAlike
4.0 International License.

You are free:

to Share—to copy, distribute, and transmit the work
to Remix—to adapt the work

Under the following conditions:

Attribution—You must attribute the work in the following manner:
CKMath K–8 was originally developed by Open Up Resources and authored by Illustrative Mathematics, https://www.illustrativemathematics.org,
and is copyrighted as 2017–2019 by Open Up Resources. It is licensed under the Creative Commons Attribution 4.0 International License (CC BY 4.0). The Open Up Resources K–8 Math Curriculum is available at: https://www.openupresources.org/math-curriculum/.

Adaptations and updates to the IM K–8 Math English language learner supports and the additional English assessments marked as "B" are copyright 2019 by Open Up Resources and licensed under the Creative Commons Attribution 4.0 International License (CC BY 4.0).

Adaptations and updates to the IM K–8 Math Spanish translation of assessments marked as "B" are copyright 2019 by Illustrative Mathematics. These adaptions and updates are licensed under the Creative Commons Attribution 4.0 International License (CC BY 4.0).

This particular work is based on additional work of the Core Knowledge® Foundation (www.coreknowledge.org) made available through licensing under a Creative Commons Attribution-Non Commercial-Share Alike 4.0 International License. This does not in any way imply that the Core Knowledge Foundation endorses this work.

Noncommercial—You may not use this work for commercial purposes.

Share Alike—If you alter, transform, or build upon this work, you may distribute the resulting work only under the same or similar license to this one.

With the understanding that:

For any reuse or distribution, you must make clear to others the license terms of this work. The best way to do this is with a link to this web page:

https://creativecommons.org/licenses/by-nc-sa/4.0/

Copyright © 2023 Core Knowledge Foundation
www.coreknowledge.org

All Rights Reserved.

Core Knowledge®, Core Knowledge Curriculum Series™, Core Knowledge Math™ and CKMath™ are trademarks of the Core Knowledge Foundation.

Trademarks and trade names are shown in this book strictly for illustrative and educational purposes and are the property of their respective owners. References herein should not be regarded as affecting the validity of said trademarks and trade names.

ISBN: 979-8-88970-978-7:

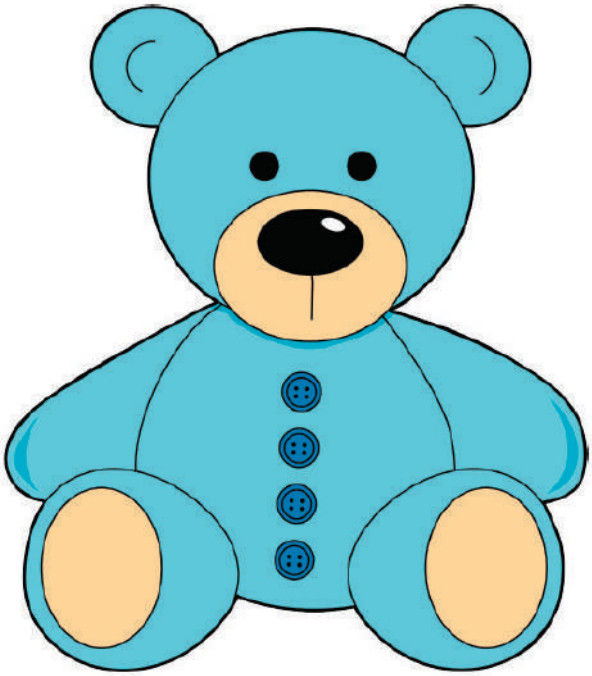

Flat Shapes All Around Us

Student Workbook

Core Knowledge Mathematics™

Flat Shapes All Around Us

Table of Contents

Lesson 1 **What We Know About Shapes** 1
Lesson 2 **Match Shapes** 9
Lesson 3 **Describe and Compare Shapes** 19
Lesson 4 **Describe, Compare, and Sort Shapes** 25
Lesson 5 **Circles and Triangles** 33
Lesson 6 **Rectangles and Squares** 43
Lesson 7 **Build with Straws** 53
Lesson 8 **Draw Shapes** 61
Lesson 9 **Shapes Are Everywhere** 83
Lesson 10 **Put Together Pattern Blocks** 97
Lesson 11 **Same Shapes** 109
Lesson 12 **More than One Way to Make a Shape** 127
Lesson 13 **Describe and Match Shapes** 139
Lesson 14 **Shapes in Art** 147
Lesson 15 **Animal Shape Stamp Art (optional)** 156

Cumulative Practice Problems

Section A: **Exploring Shapes in Our Environment** 160
Section B: **Making Shapes** 172

Lesson 1: What We Know About Shapes

- Let’s find and talk about shapes.

Warm-up: Which One Doesn’t Belong: Teddy Bears

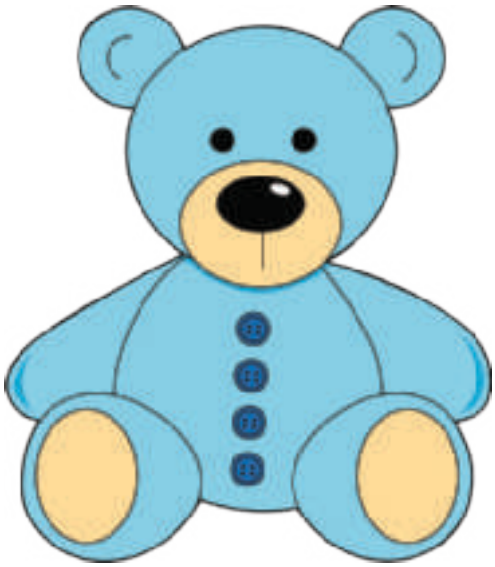

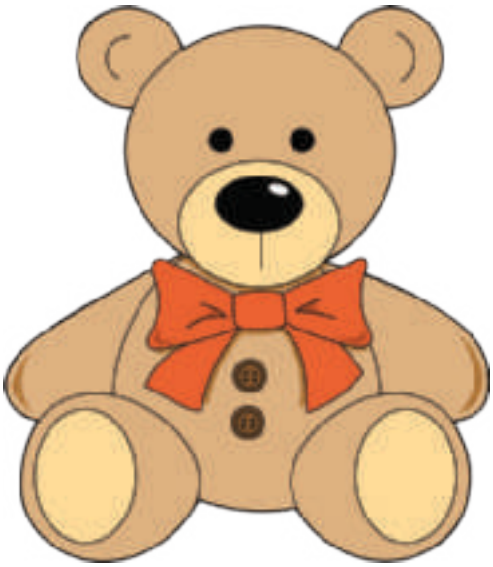

Which one doesn’t belong?

A

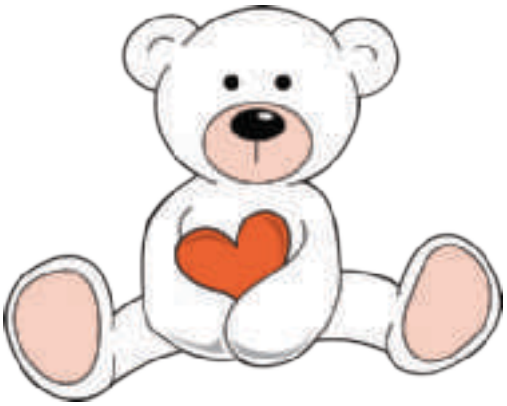

B

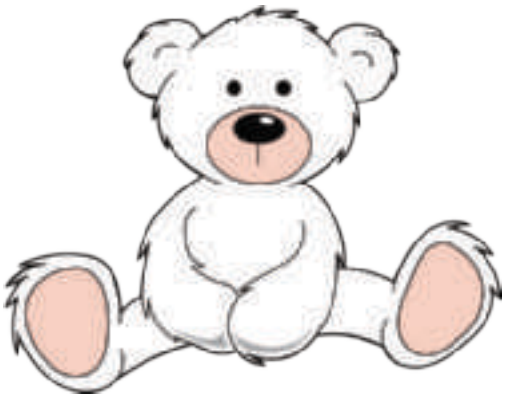

C

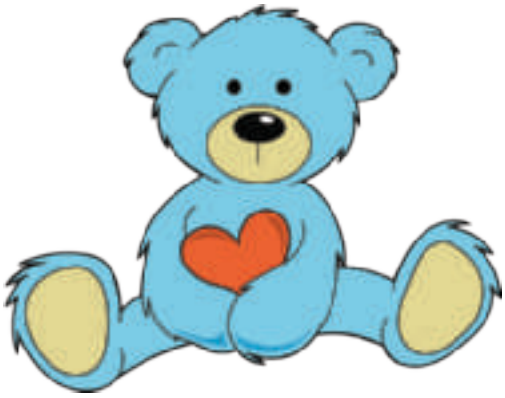

1.2: Shapes in a Picture

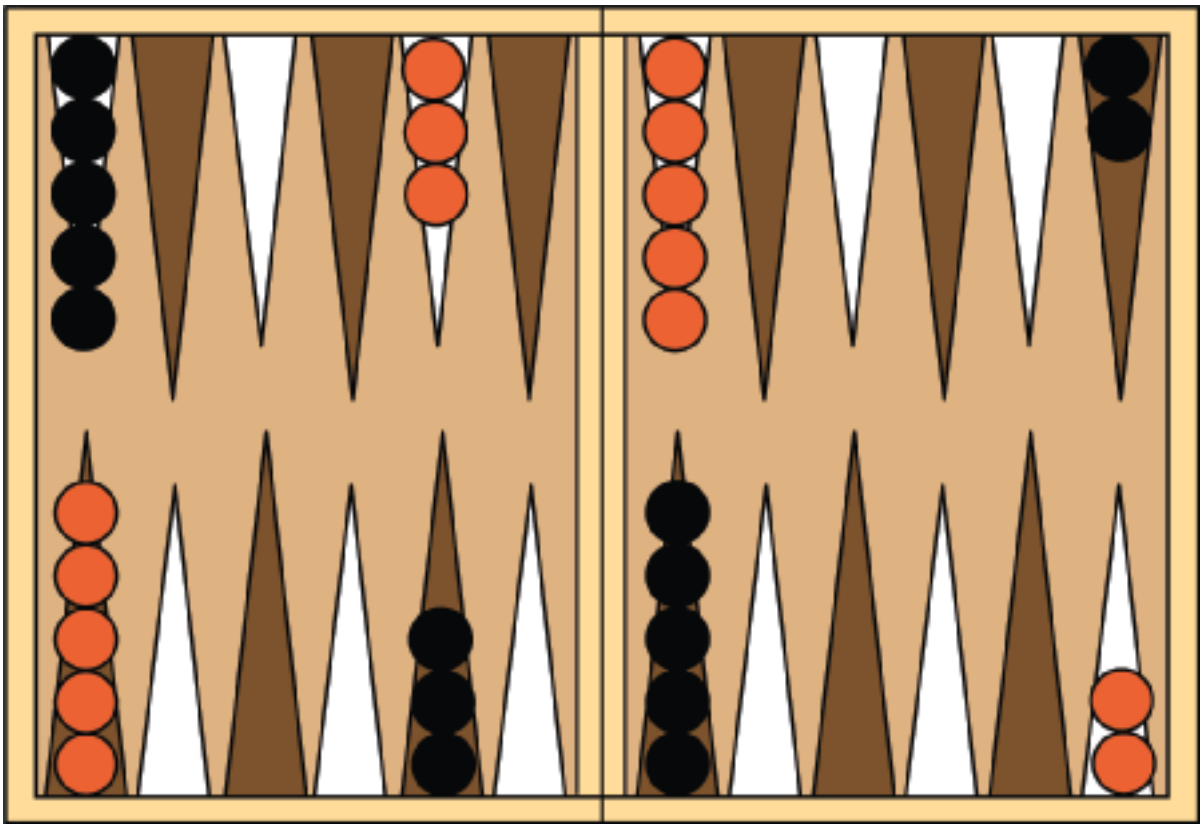

1.3: Centers: Choice Time

Choose a center.

Picture Books

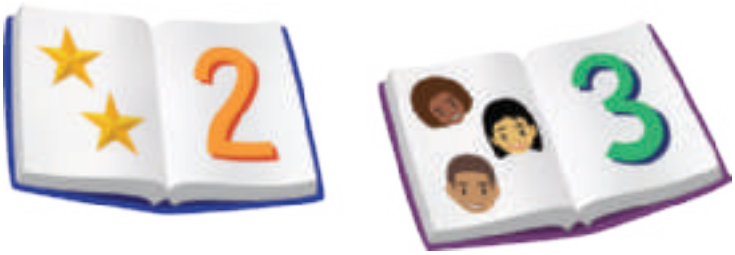

Bingo

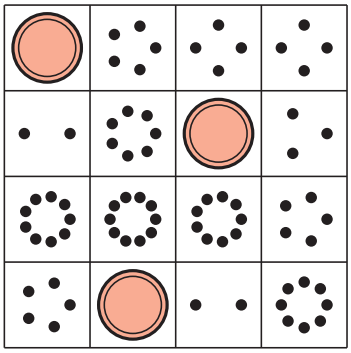

Shake and Spill

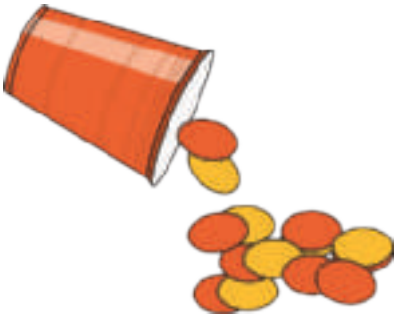

Lesson 2: Match Shapes

- Let’s find shapes that are the same.

Warm-up: Which One Doesn’t Belong: Buttons

Which one doesn’t belong?

A

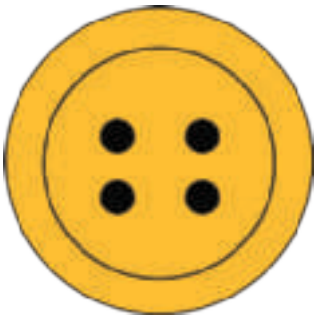

B

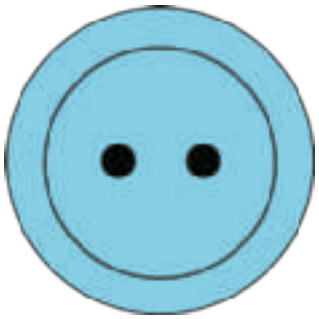

C

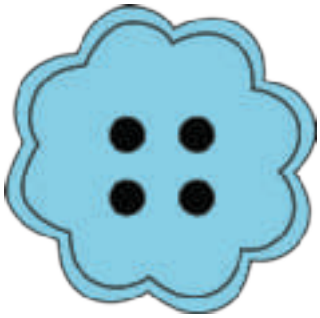

D

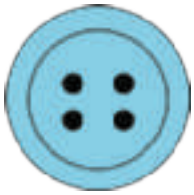

2.1: Match Objects and Shapes

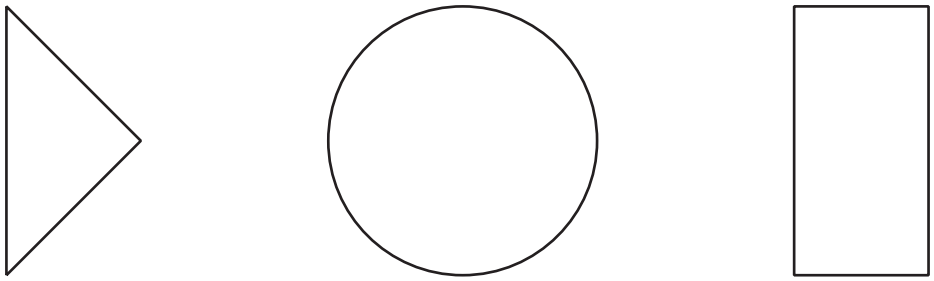

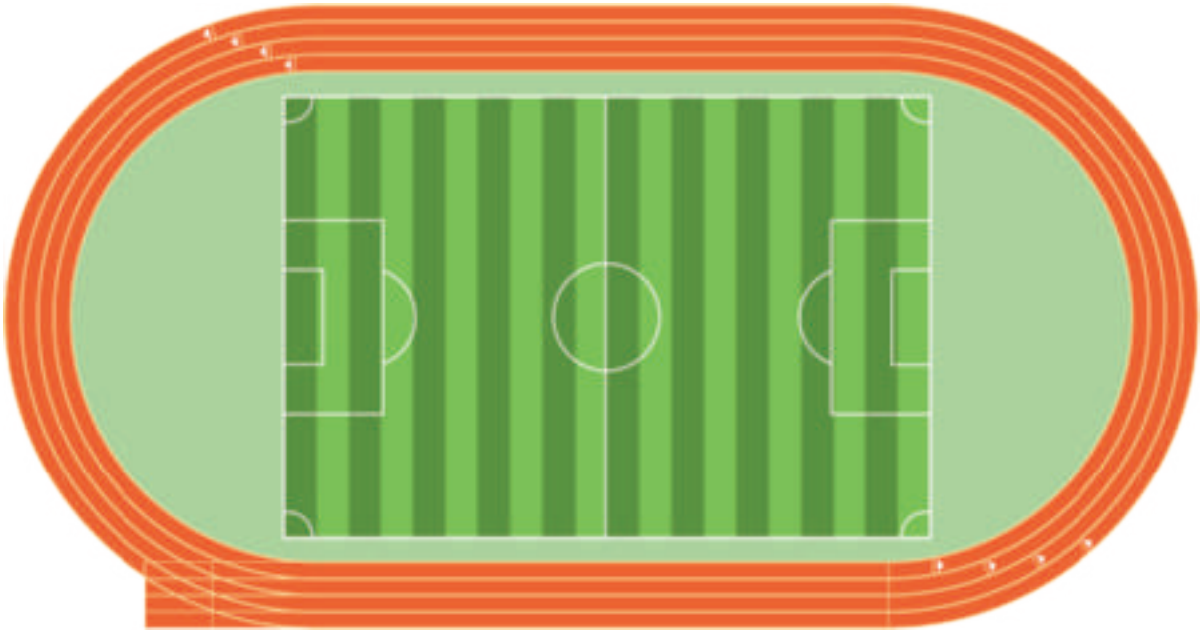

Draw a line to match each shape to the object that it looks like.

2.2: Which Shape is the Same?

Color the shape that is the same as the first shape in each row.

1.

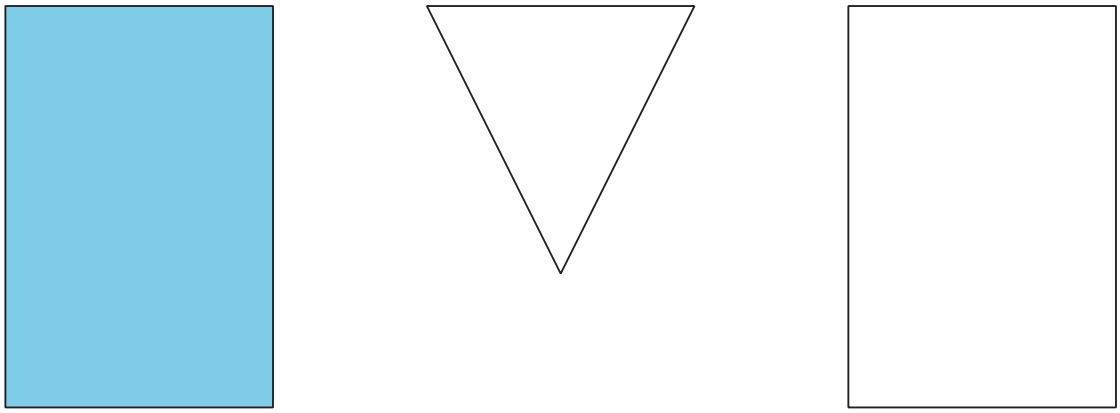

2.

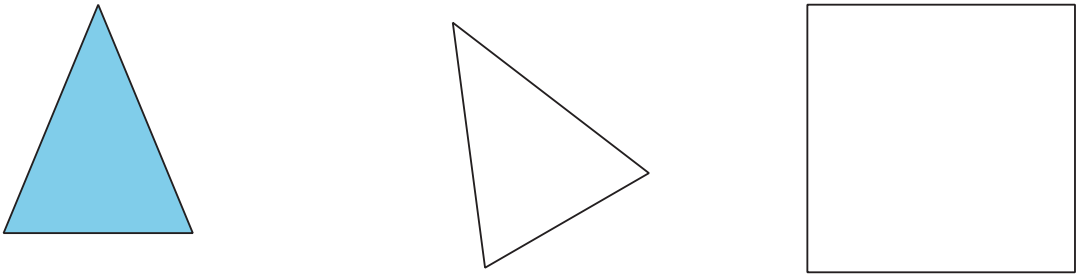

3.

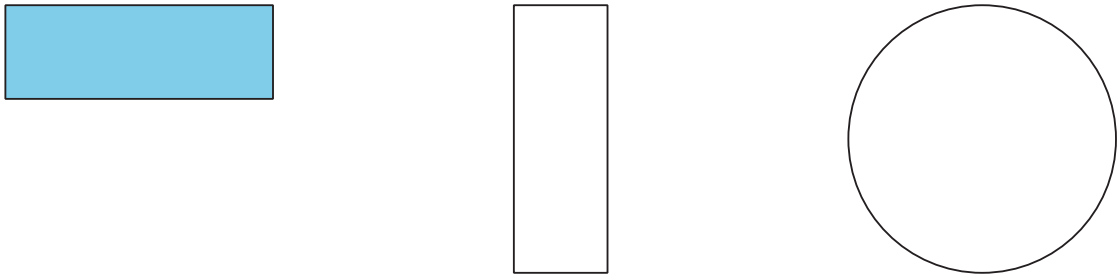

4.

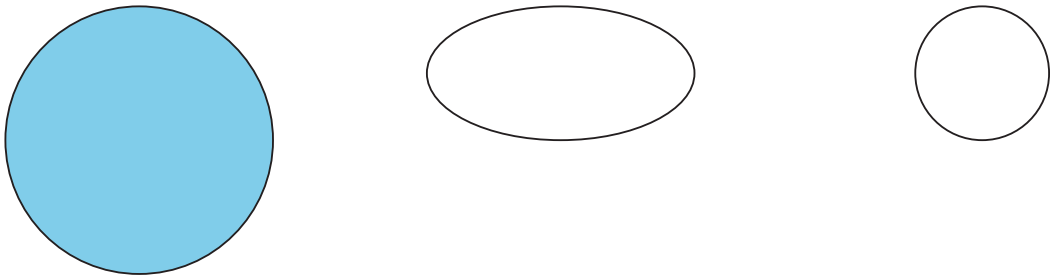

5.

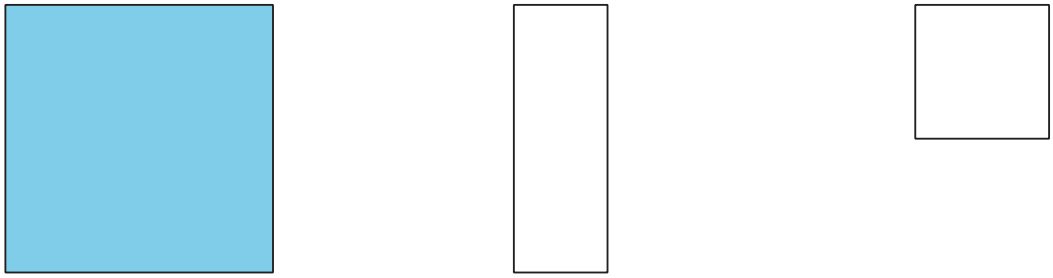

6.

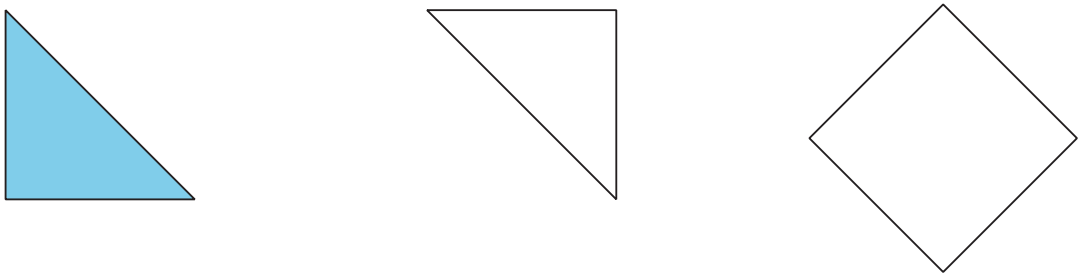

2.3: Centers: Choice Time

Choose a center.

Picture Books

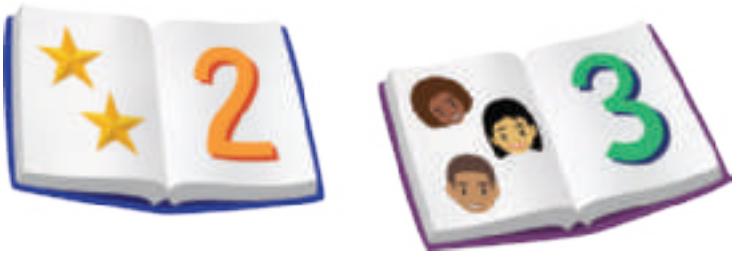

Bingo

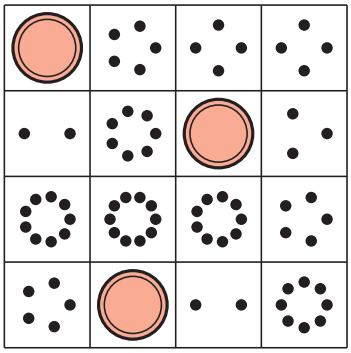

Shake and Spill

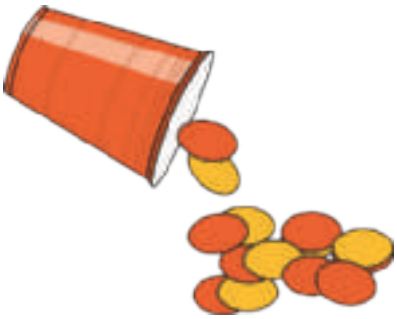

Lesson 3: Describe and Compare Shapes

- Let’s compare shapes.

Warm-up: Which One Doesn’t Belong: Compare Shapes

Which one doesn’t belong?

A

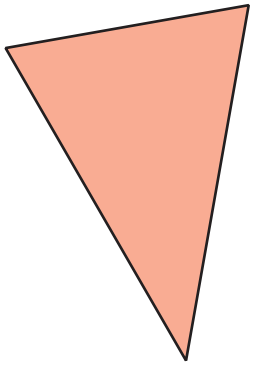

B

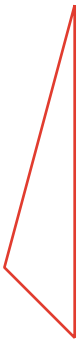

C

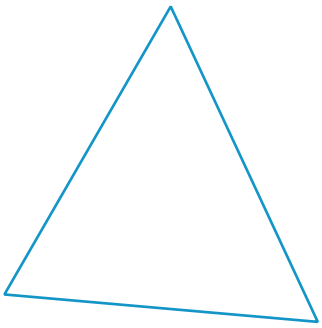

D

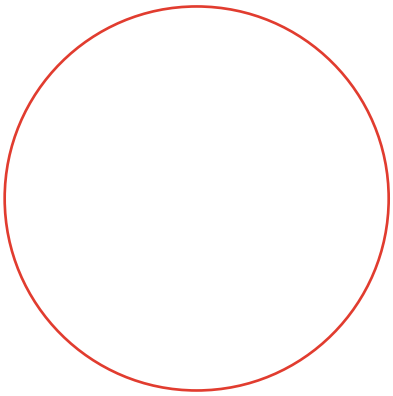

3.3: Introduce Which One, Shapes

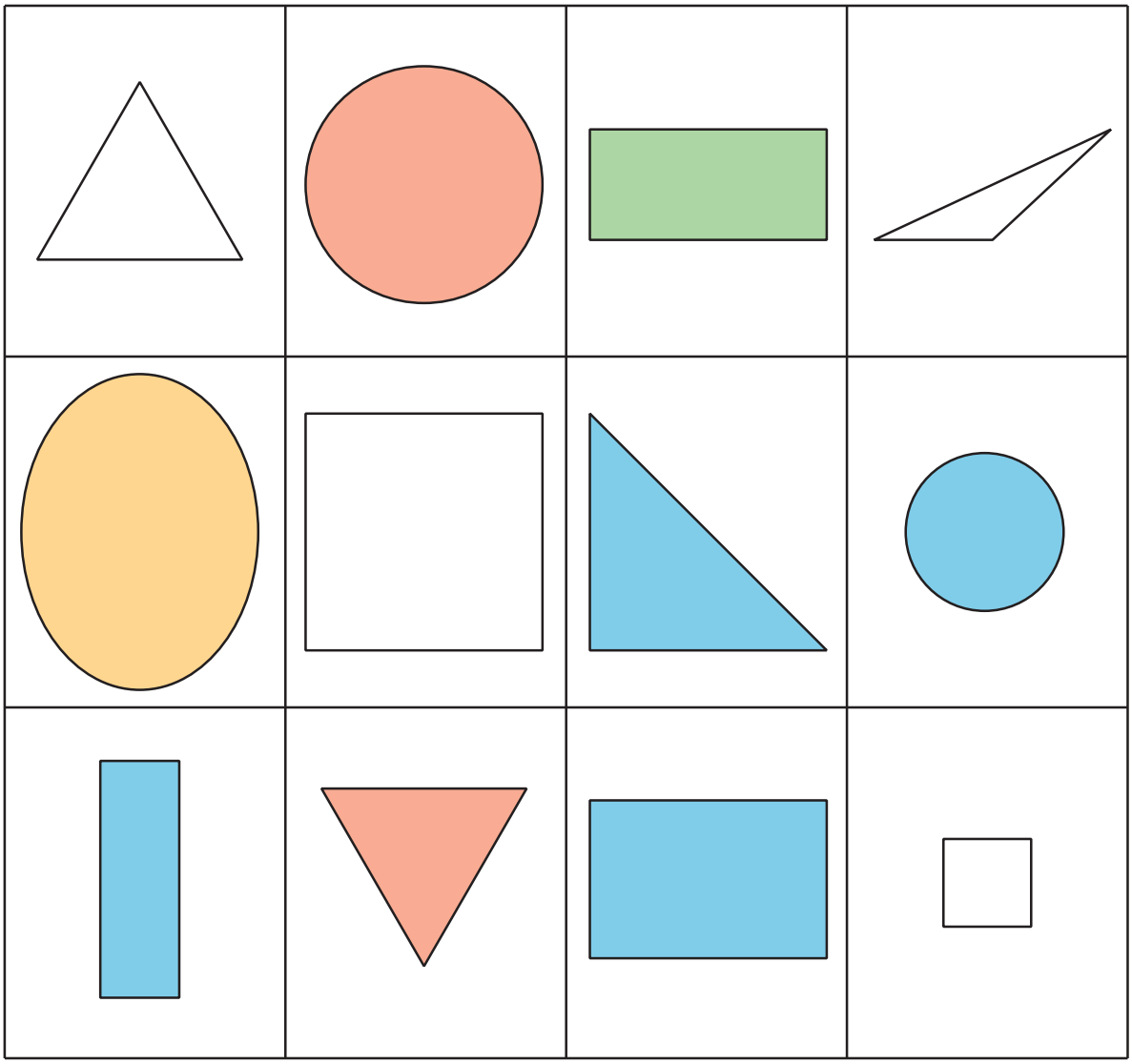

Choose a center.

Which One

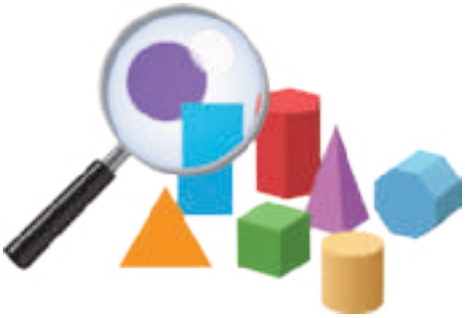

Picture Books

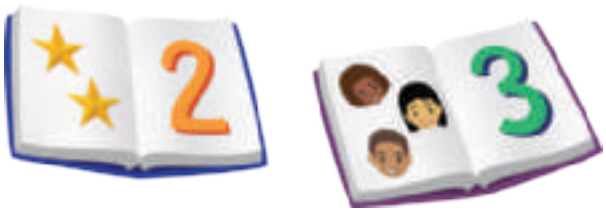

Bingo

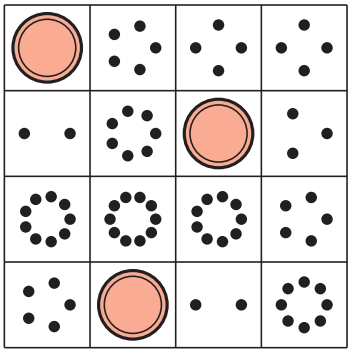

Shake and Spill

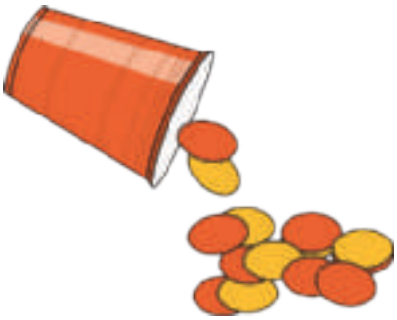

Lesson 4: Describe, Compare, and Sort Shapes

- Let’s describe and sort shapes.

4.1: Classroom Shape Hunt

Shape A

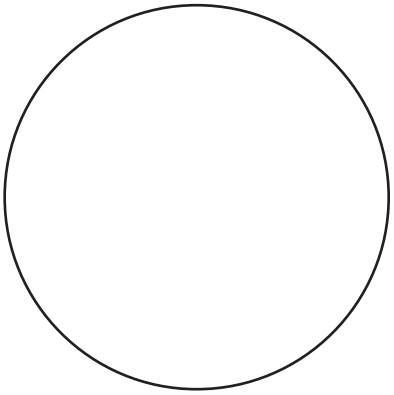

Shape B

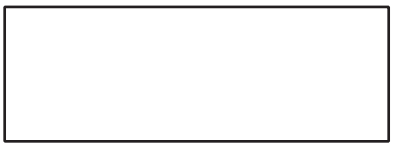

4.2: Shape Sort

4.3: Centers: Choice Time

Choose a center.

Which One

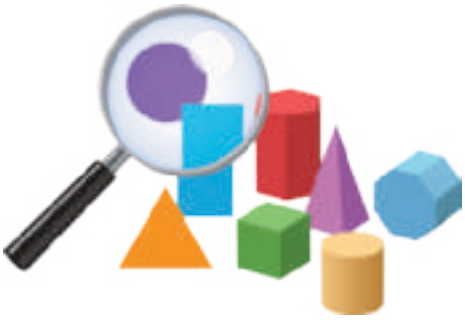

Picture Books

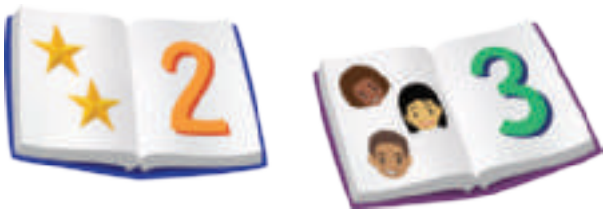

Bingo

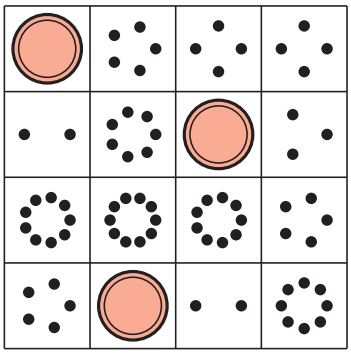

Shake and Spill

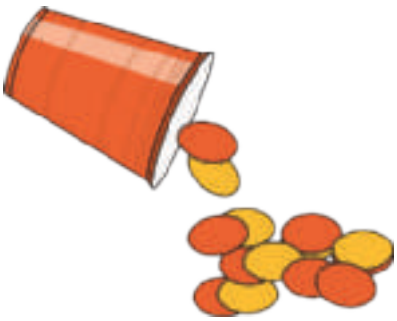

Lesson 5: Circles and Triangles

- Let’s learn the names of some shapes.

Warm-up: Which One Doesn’t Belong: Shape Attributes

Which one doesn’t belong?

A

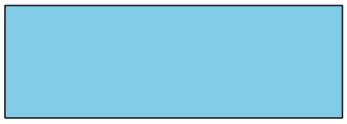

B

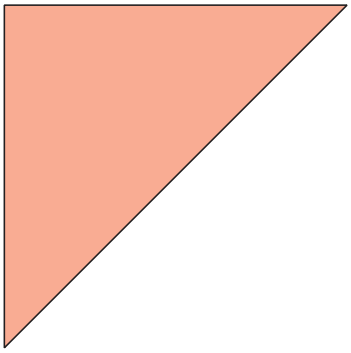

C

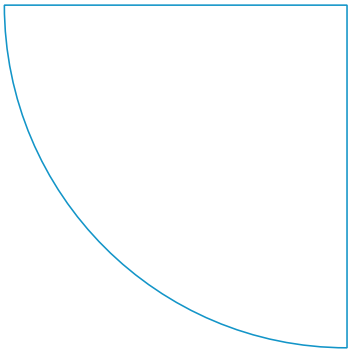

D

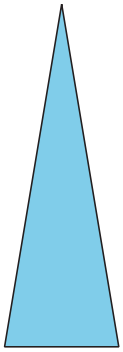

5.1:

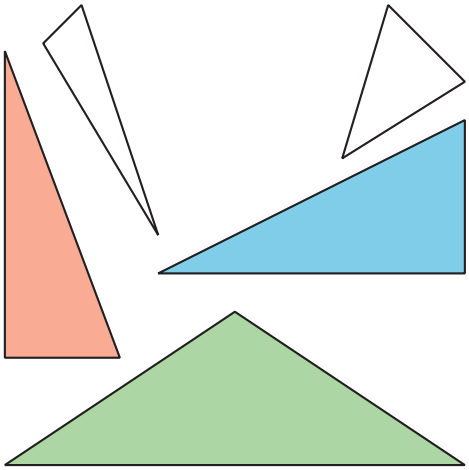

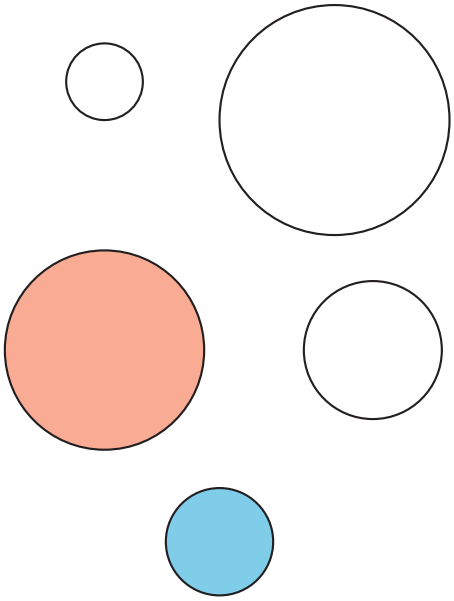

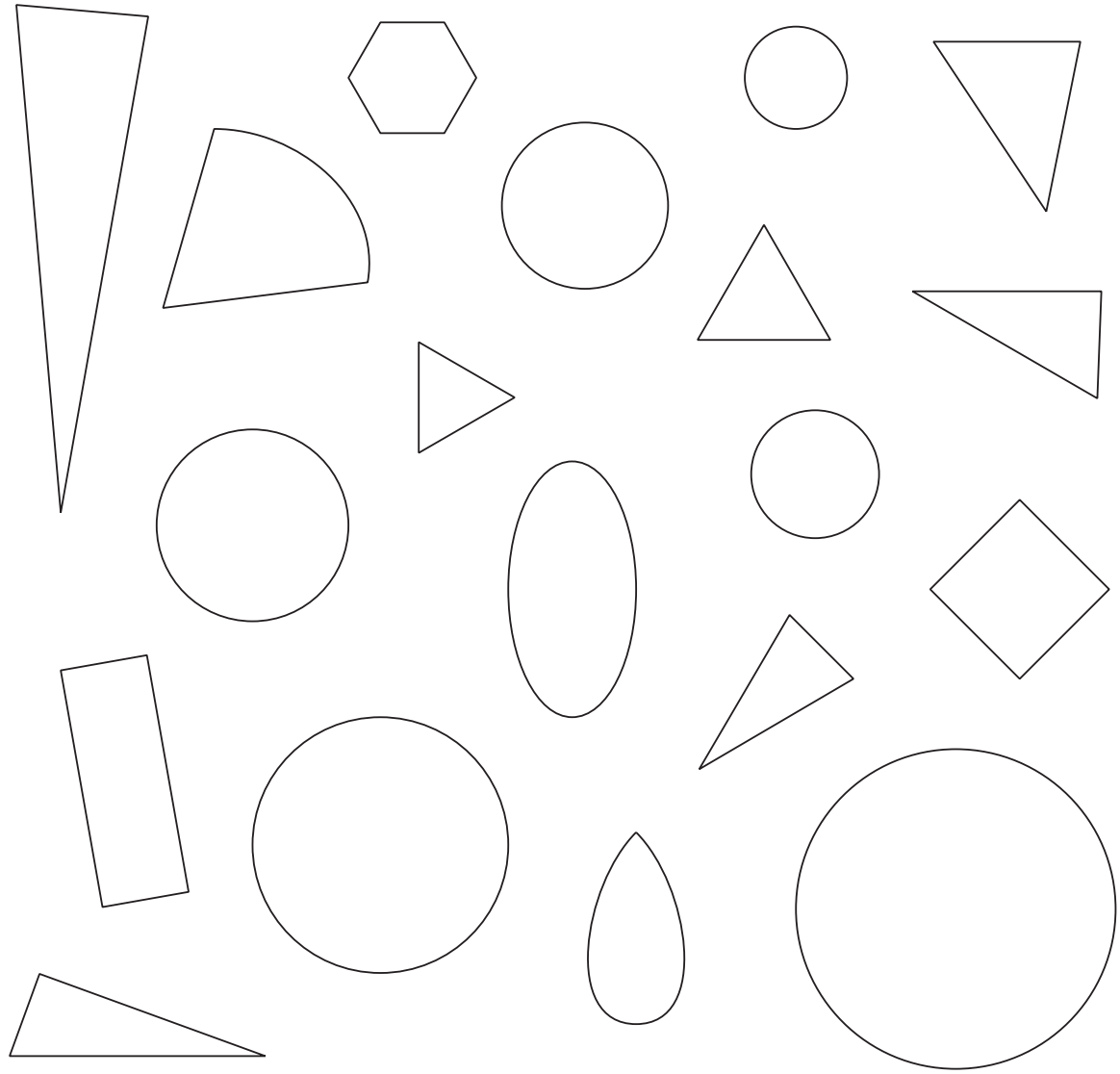

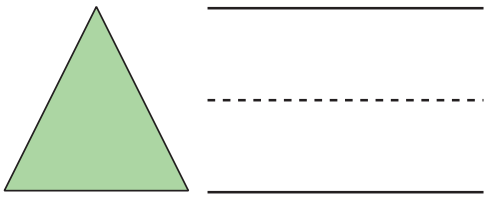

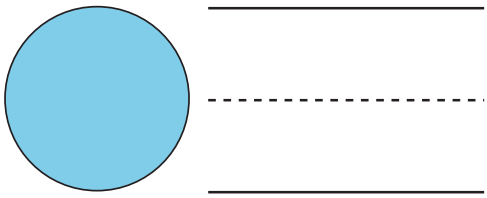

Color Circles and Triangles

5.2: Triangle Sort

Let’s put the shapes into 2 groups.

Triangle

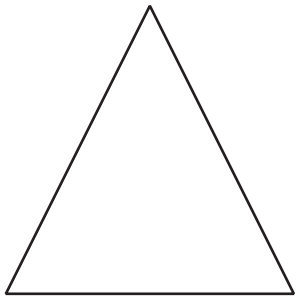

Not a Triangle

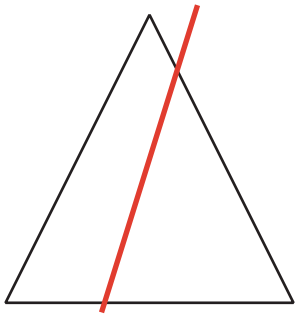

5.3: Introduce Counting Collections, Up To 20

Choose a center.

Counting Collections

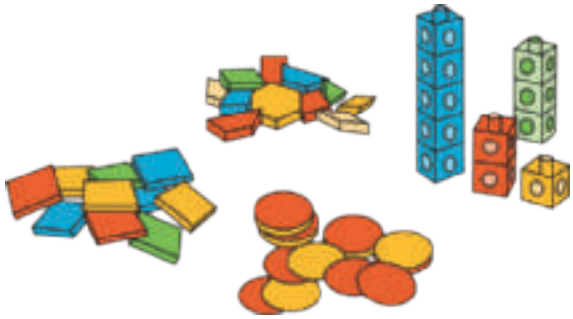

Which One

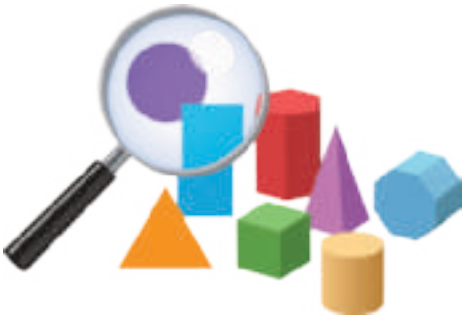

Picture Books

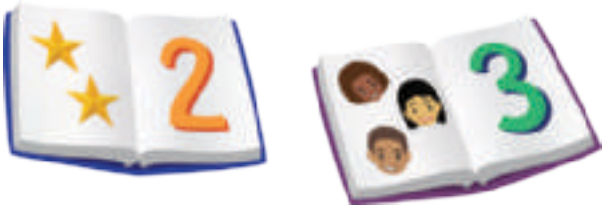

Bingo

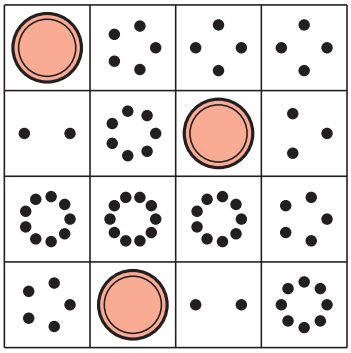

Shake and Spill

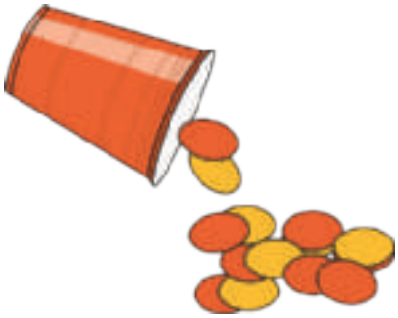

Lesson 6: Rectangles and Squares

- Let’s learn the names of some more shapes.

Warm-up: What Do You Know About Triangles?

What do you know about triangles?

6.1: Sort Rectangles

Let’s put the shapes into 2 groups.

Rectangle

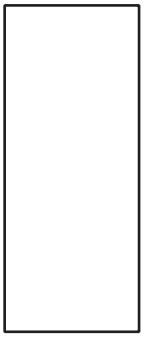

Not a Rectangle

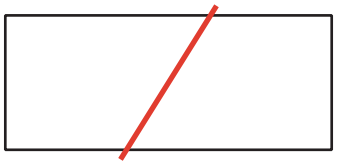

6.2:

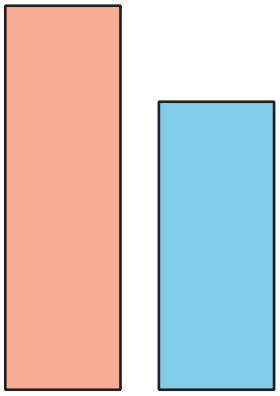

Compare Length of Rectangles

1.

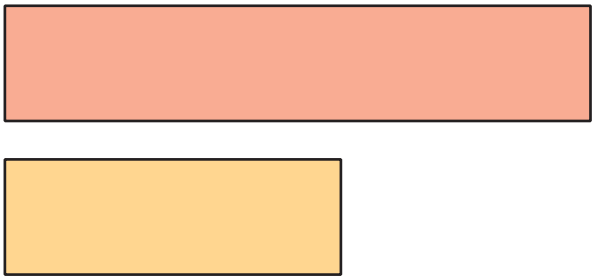

2.

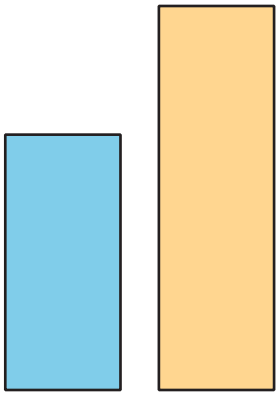

3.

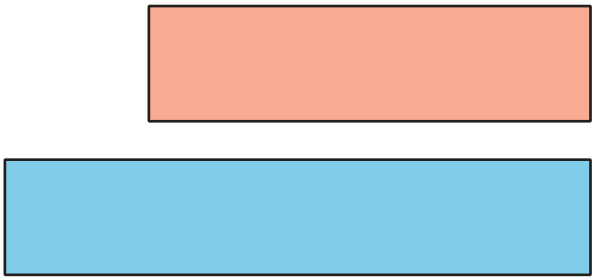

4.

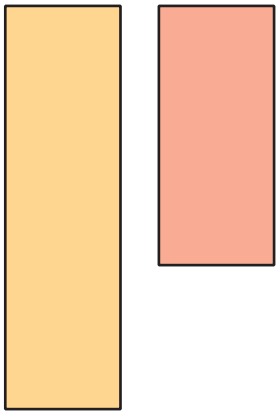

6.3: Centers: Choice Time

Choose a center.

Counting Collections

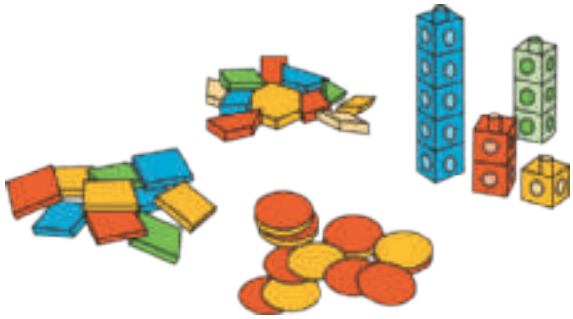

Which One

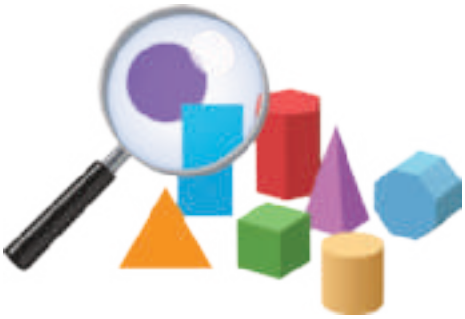

Picture Books

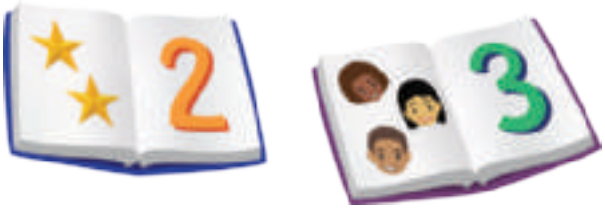

Bingo

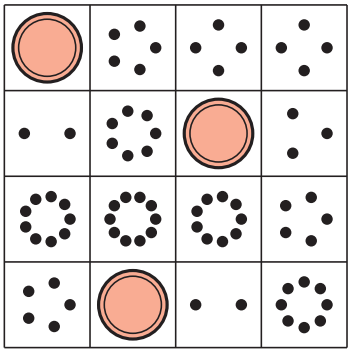

Shake and Spill

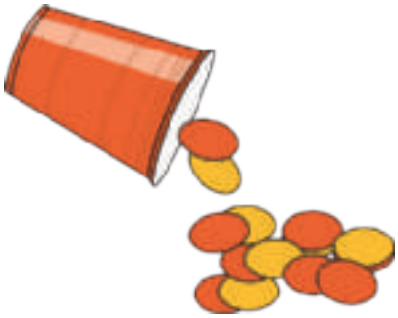

Lesson 7: Build with Straws

- Let’s make shapes with straws.

7.1: Compare Length of Straws

Let’s put the straws into 2 groups.

shorter than

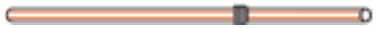

longer than

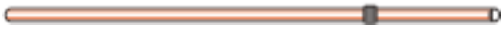

7.3:

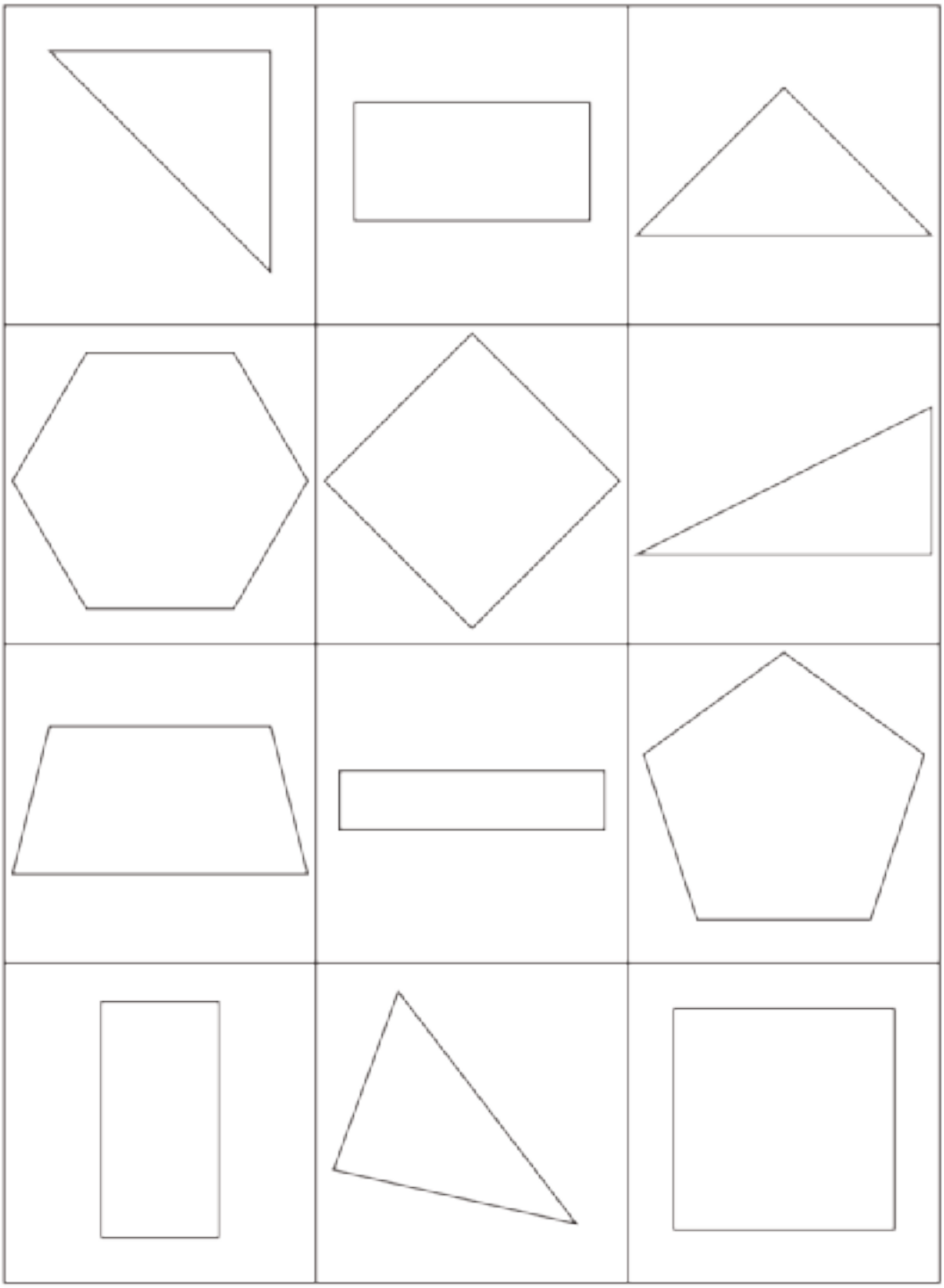

Introduce Build Shapes, Match the Flat Shape

Choose a center.

Build Shapes

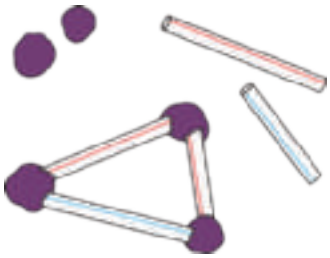

Counting Collections

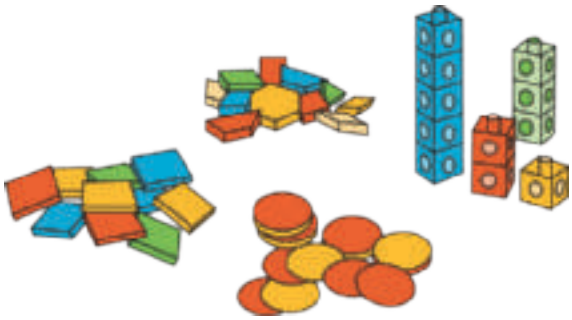

Which One

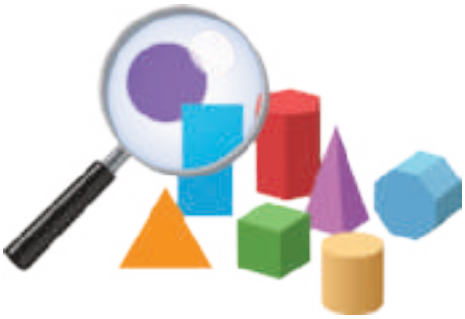

Picture Books

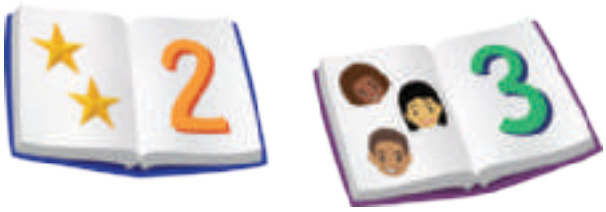

Bingo

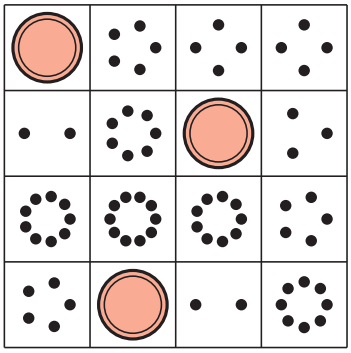

Shake and Spill

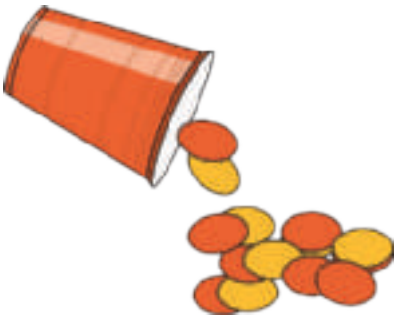

Lesson 8: Draw Shapes

- Let’s draw shapes.

Warm-up: What Do You Know About Rectangles?

What do you know about rectangles?

8.1:

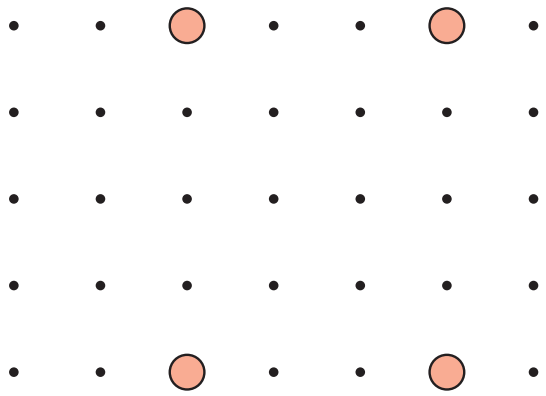

Connect the Dots

1.

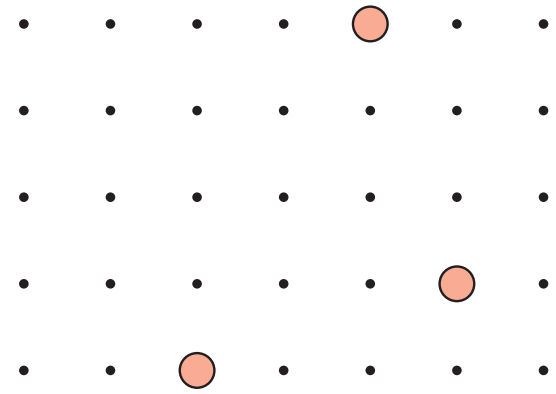

2.

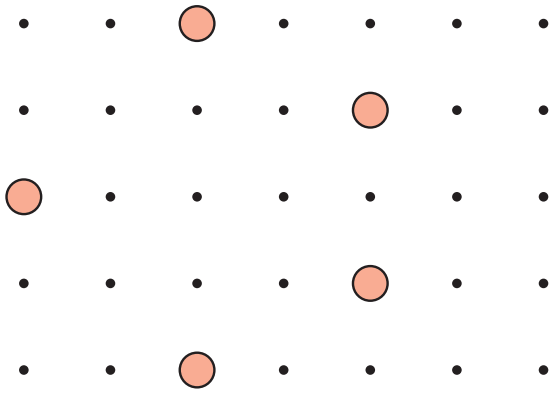

3.

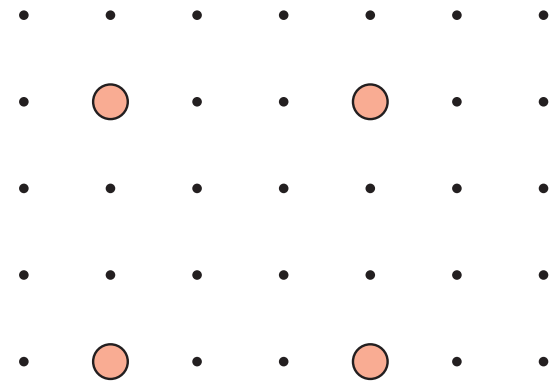

4.

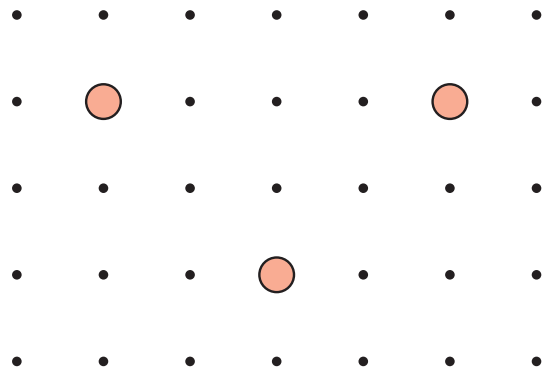

5.

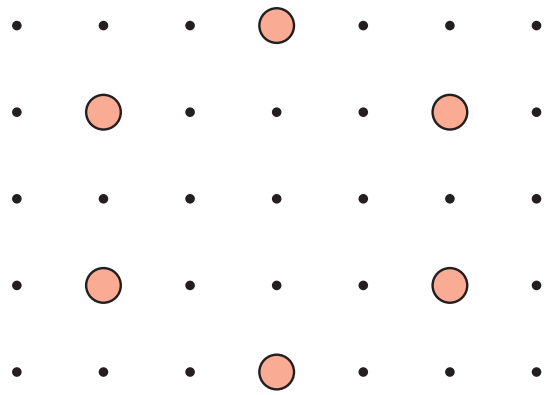

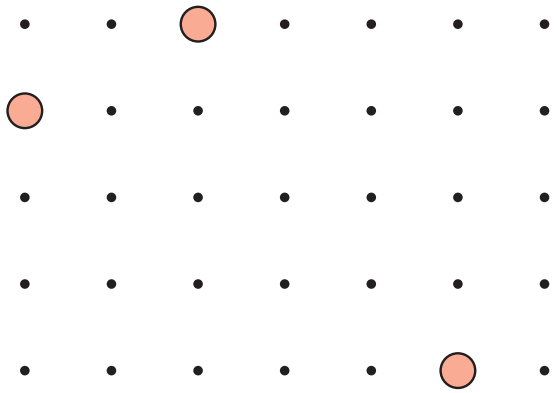

Synthesis:

8.2:

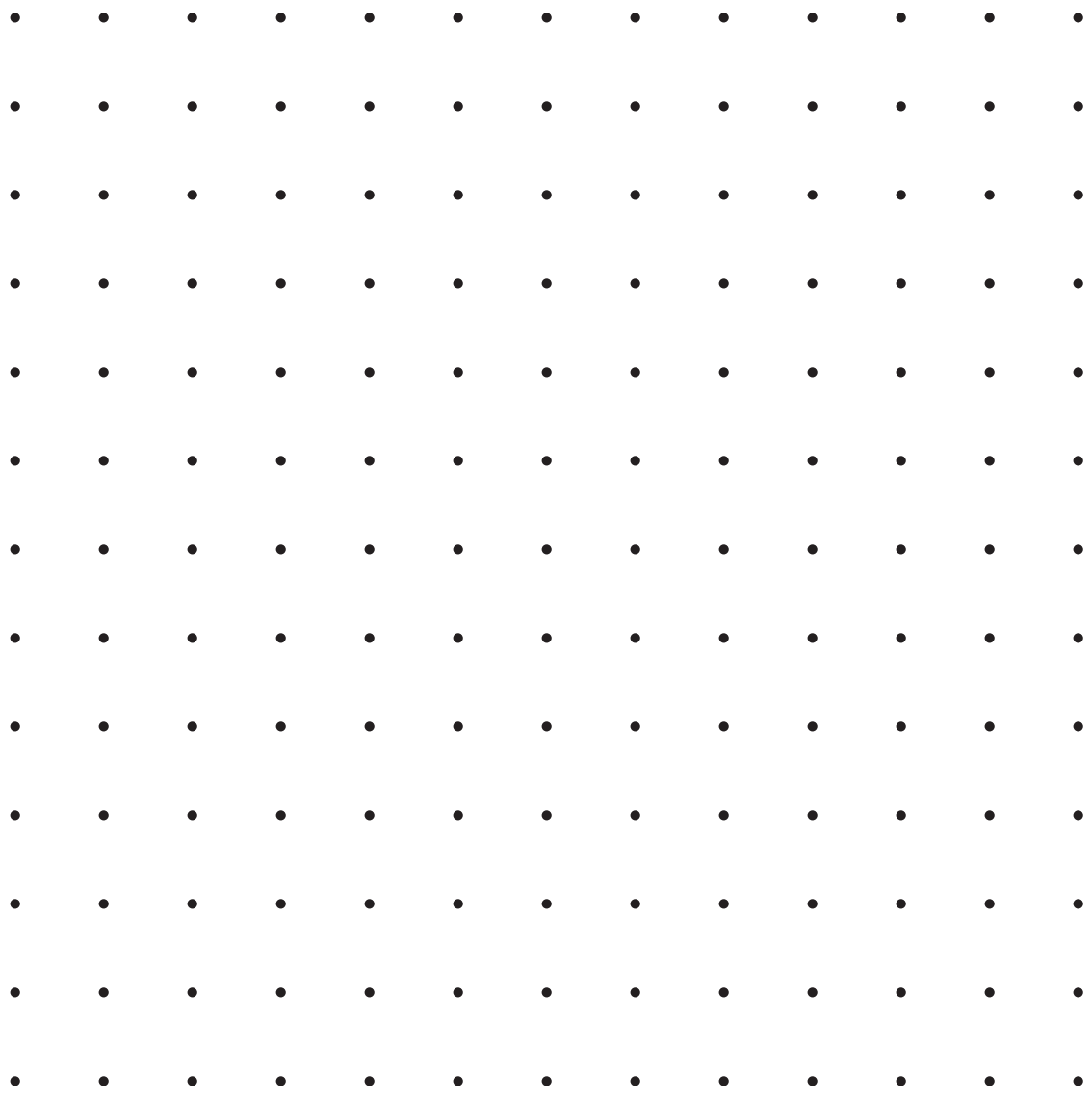

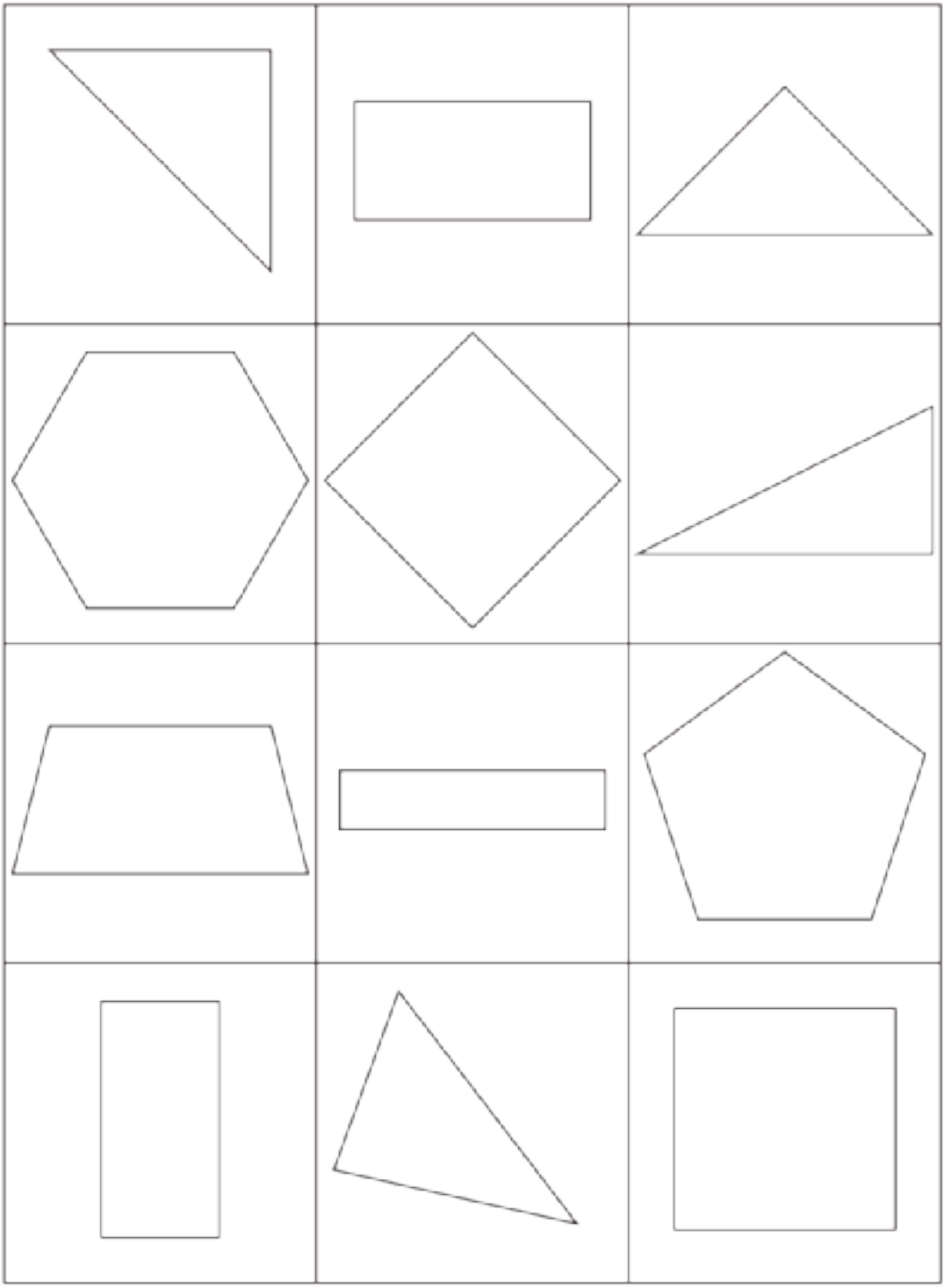

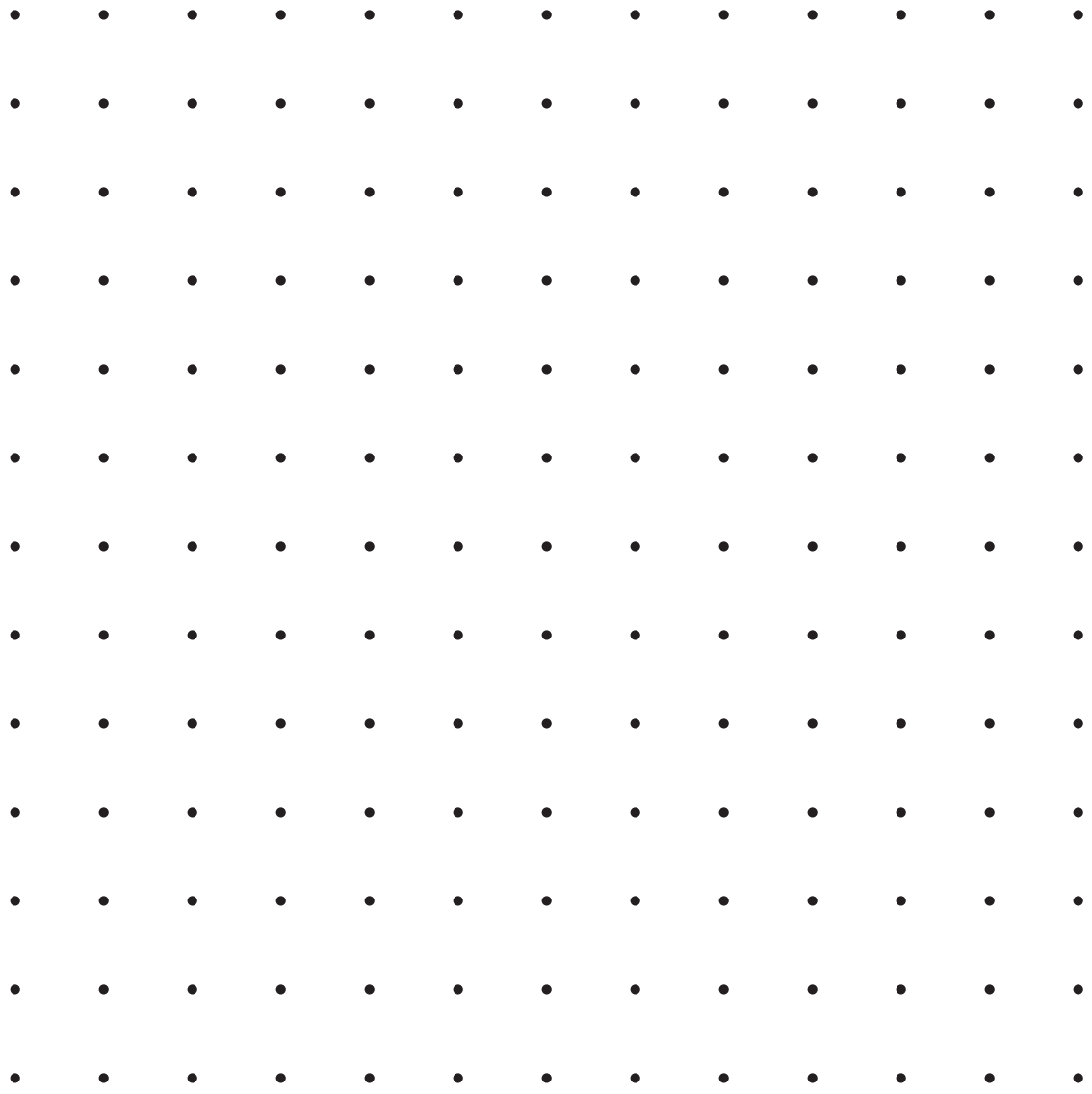

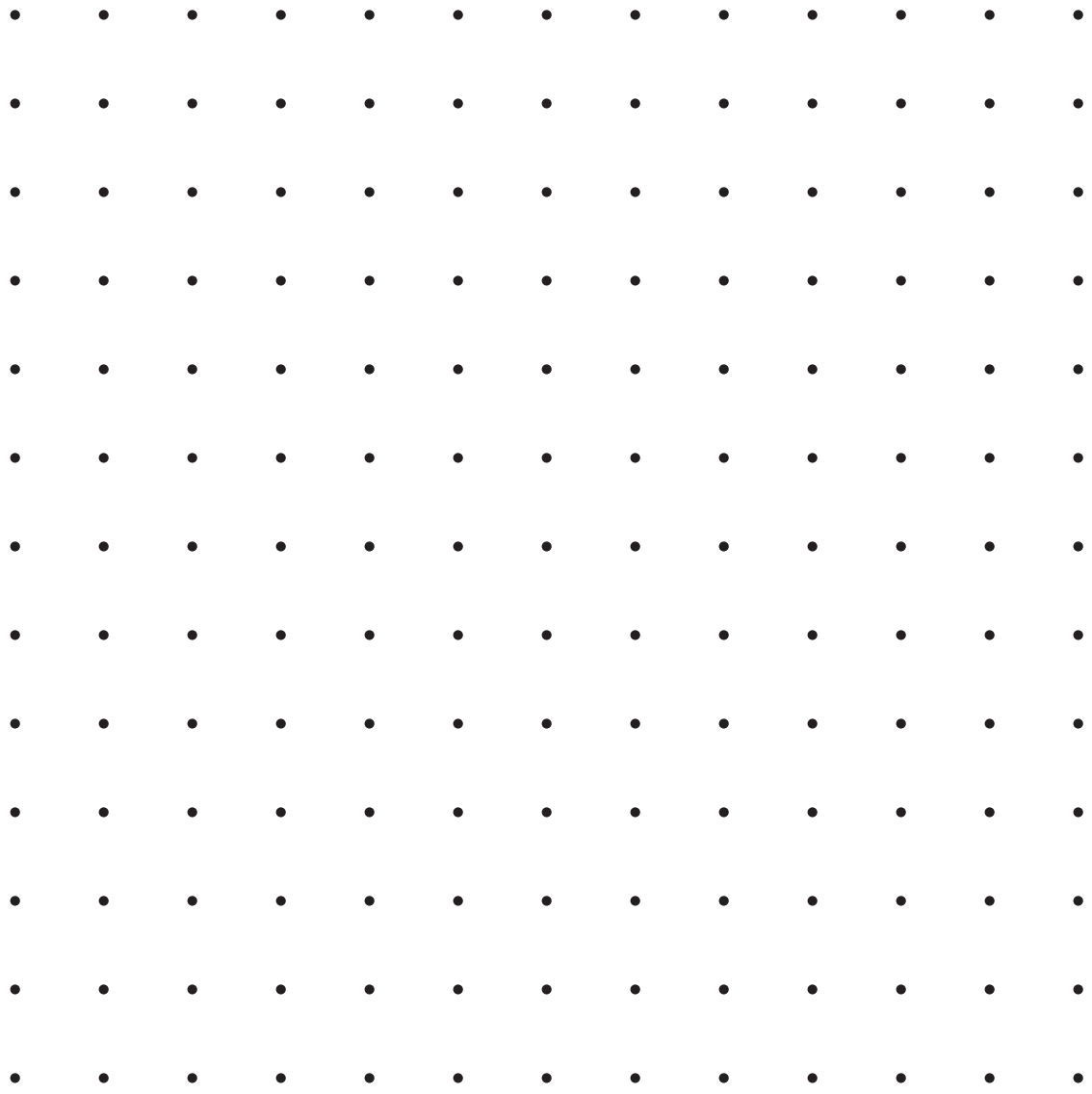

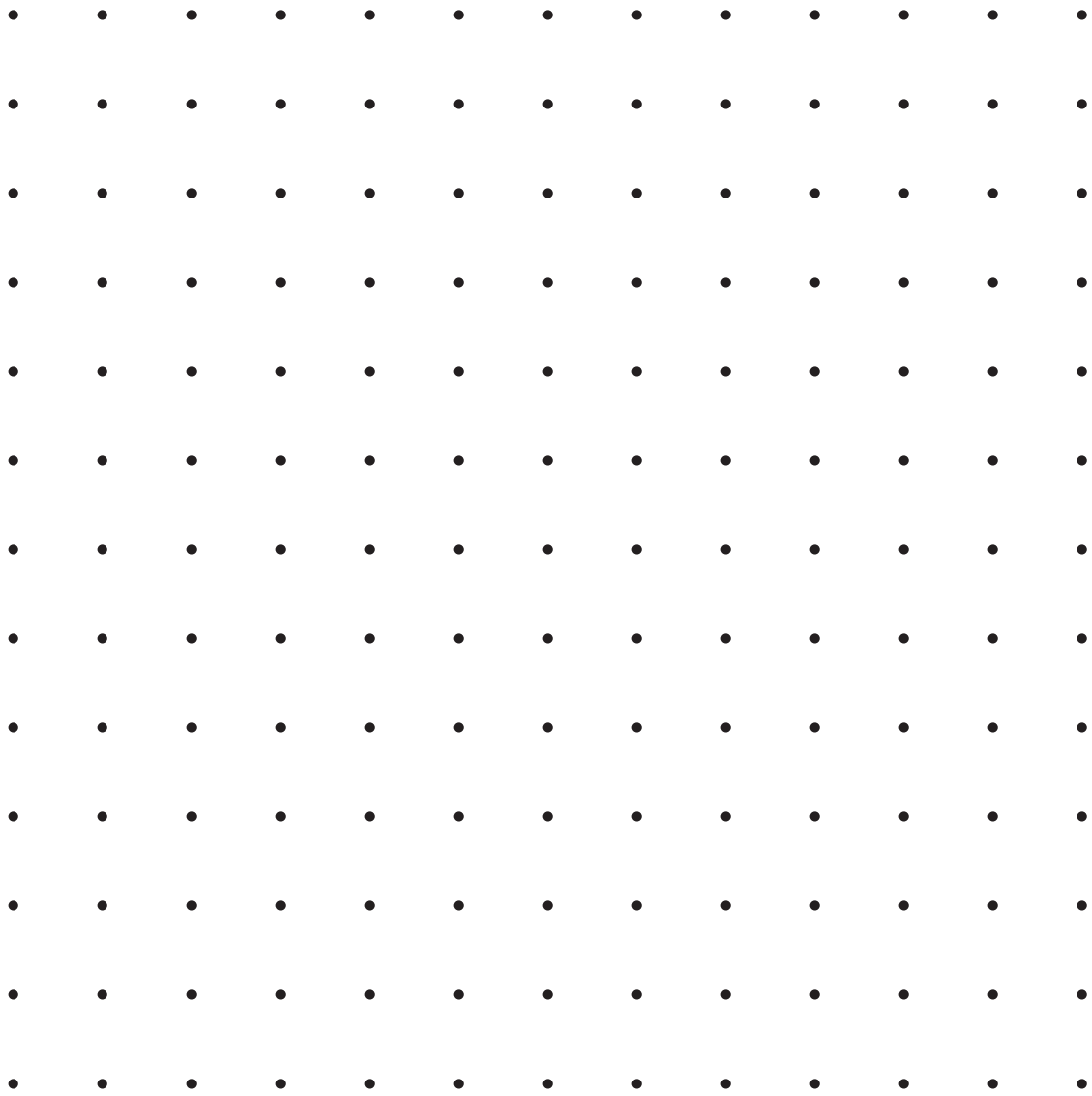

Describe and Draw Shapes

8.3:

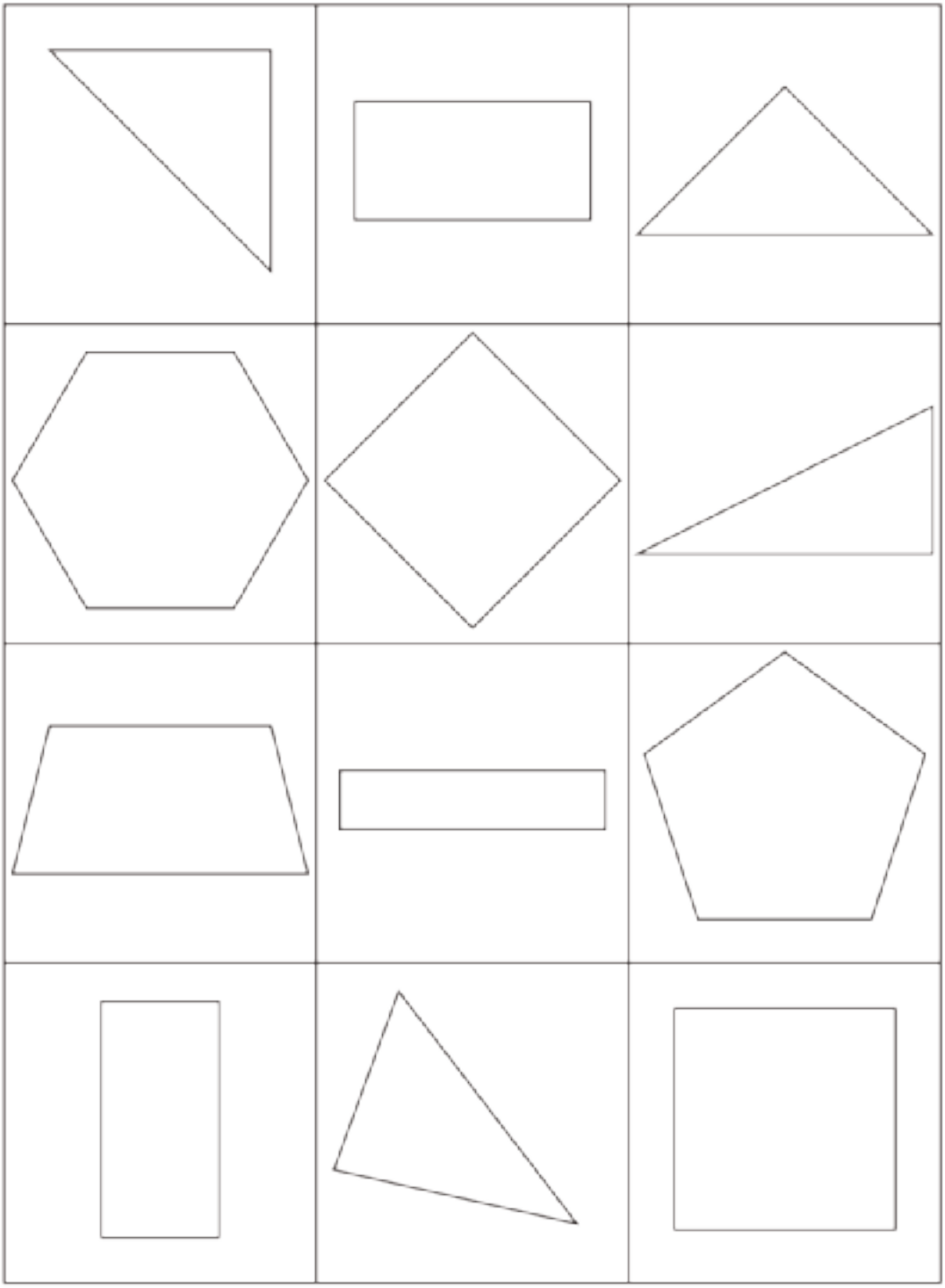

Introduce Build Shapes, Describe the Flat Shape

Choose a center.

Build Shapes

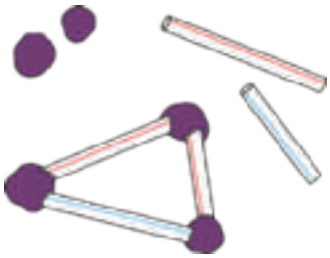

Counting Collections

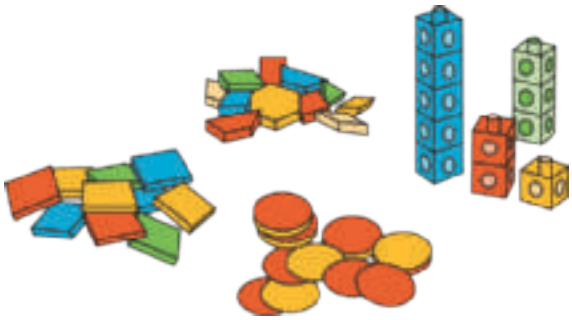

Which One

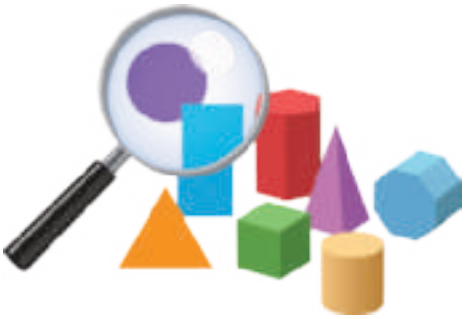

Picture Books

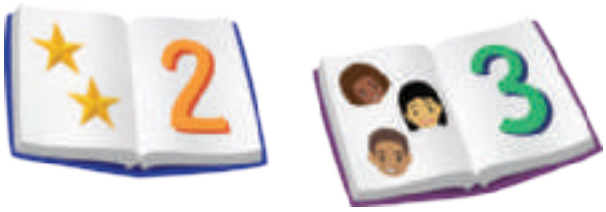

Bingo

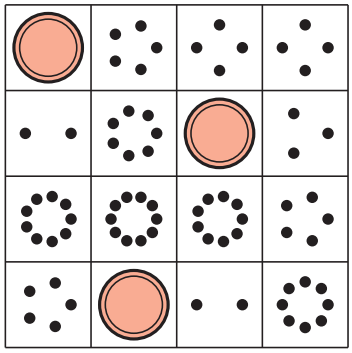

Shake and Spill

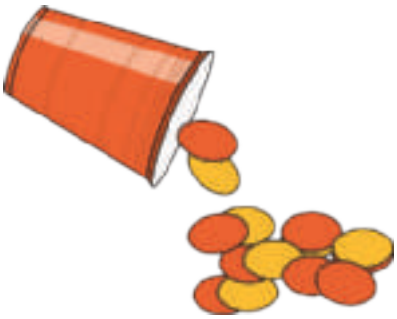

Lesson 9: Shapes Are Everywhere

- Let’s find shapes in our world.

Warm-up: Which One Doesn’t Belong: Rectangles, Squares, and Triangles

Which one doesn’t belong?

A

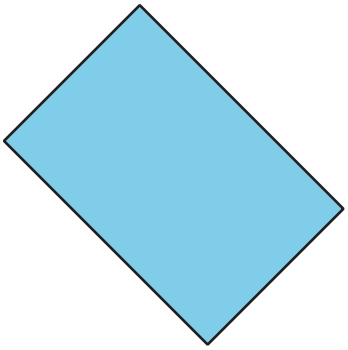

B

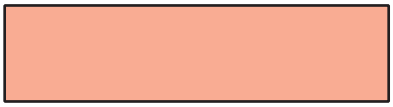

C

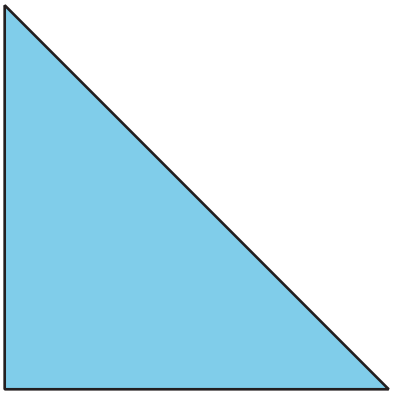

D

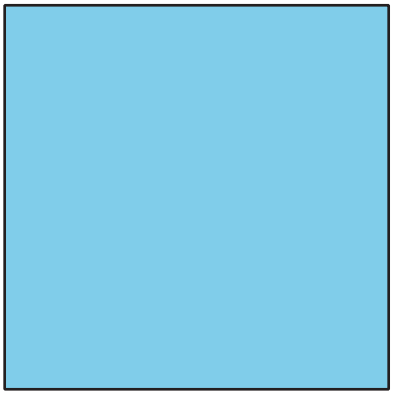

9.1:

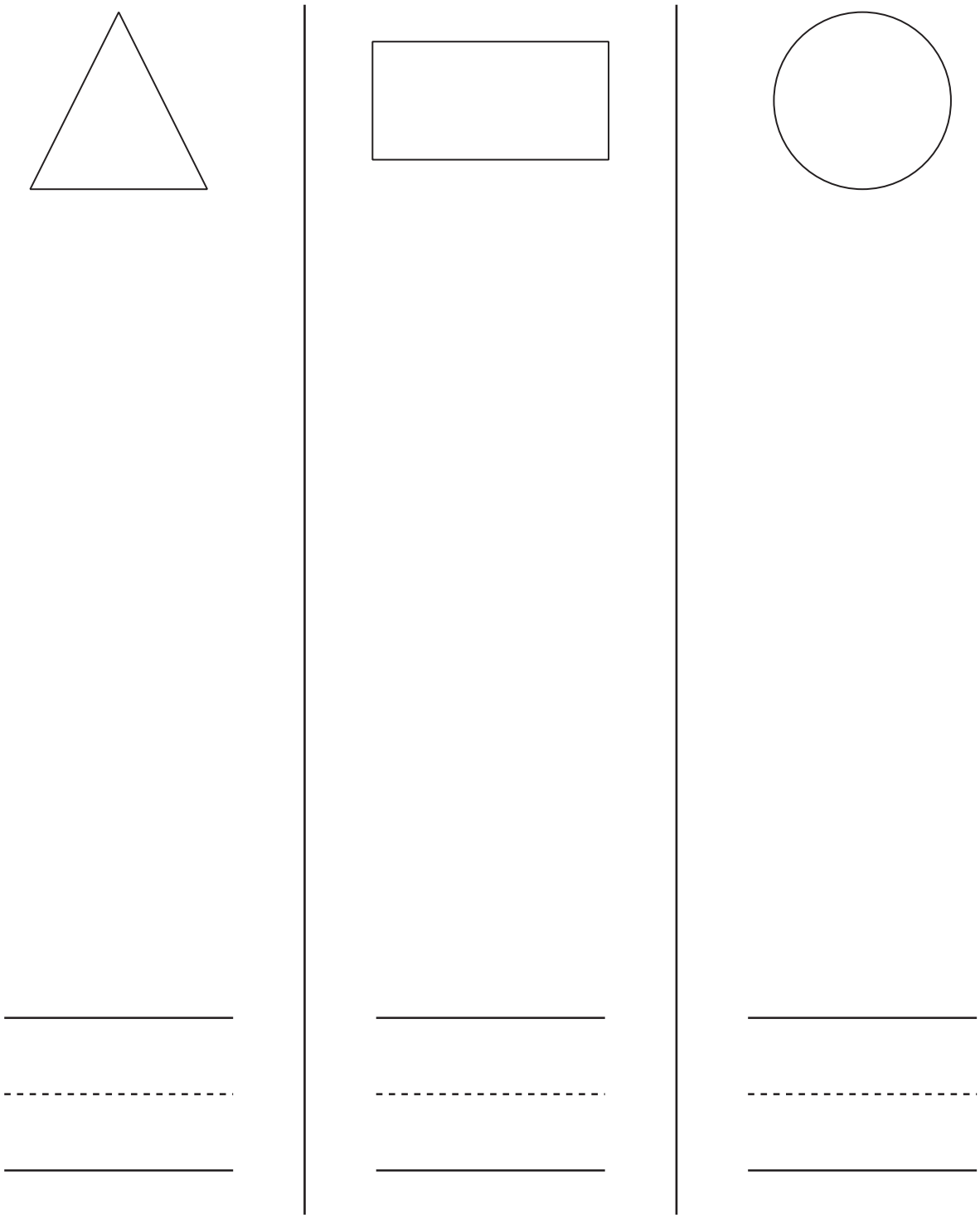

School Shape Walk

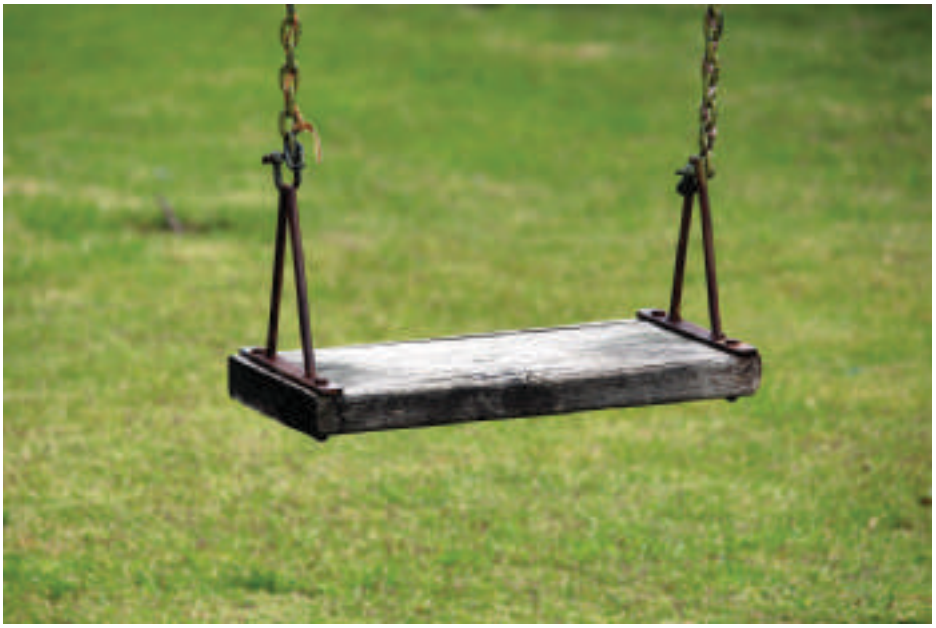

Synthesis:

9.2:

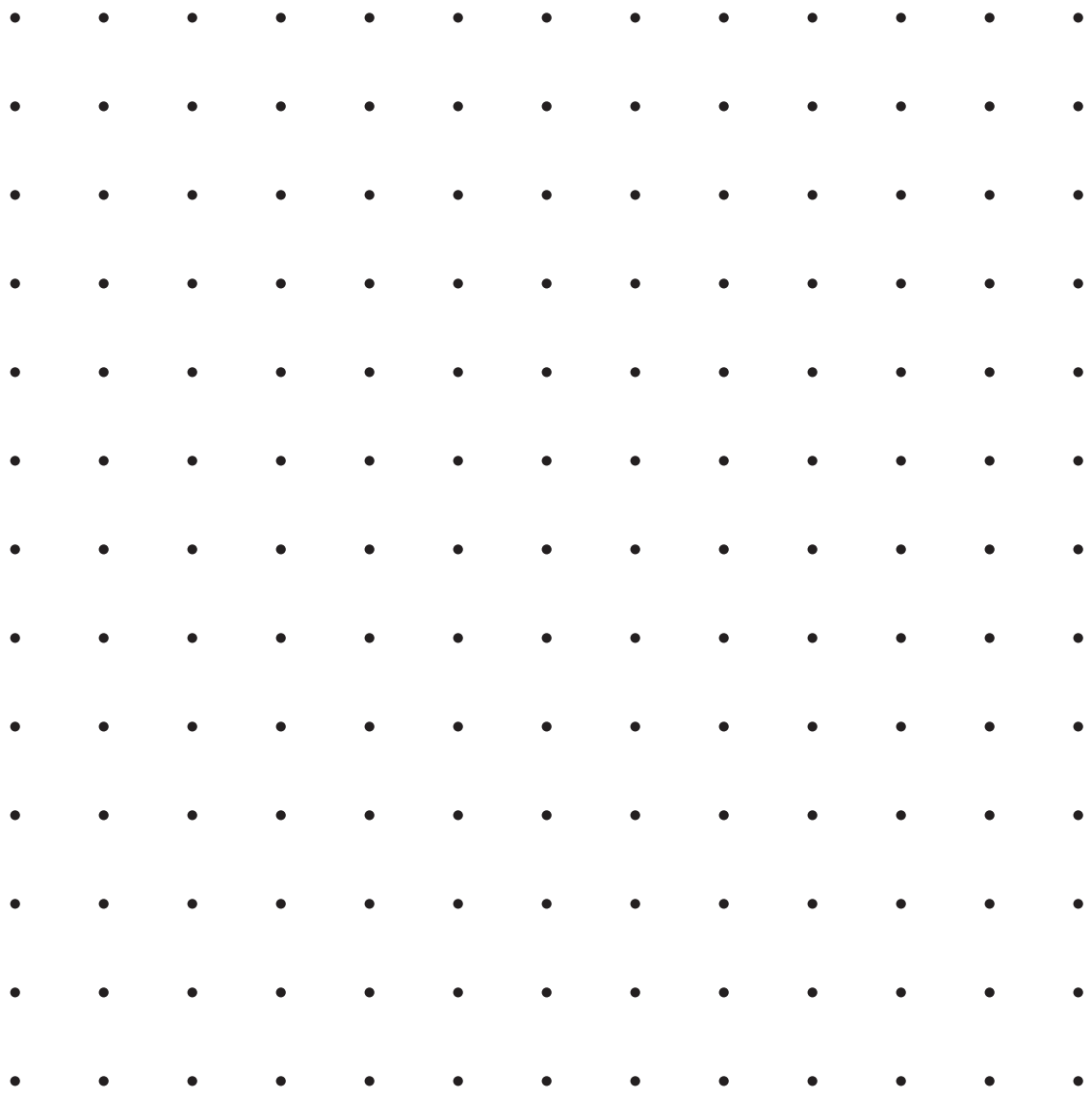

Create the Shape

9.3: Centers: Choice Time

Choose a center.

Build Shapes

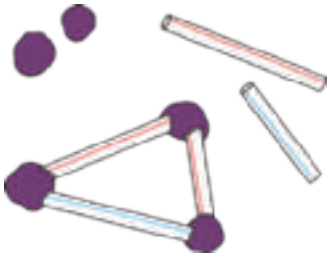

Counting Collections

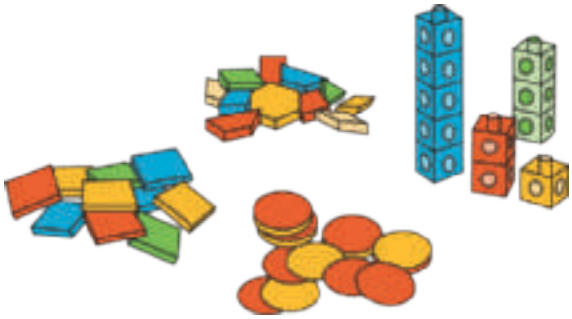

Which One

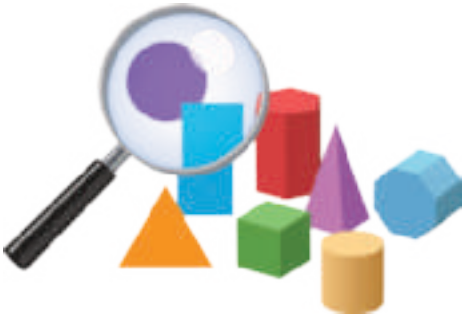

Picture Books

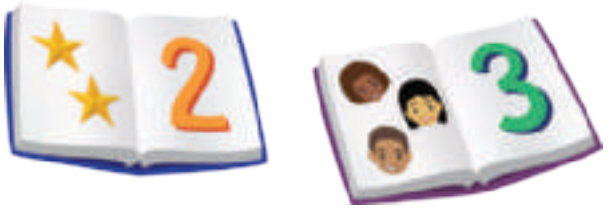

Bingo

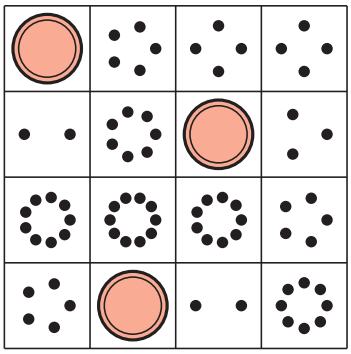

Shake and Spill

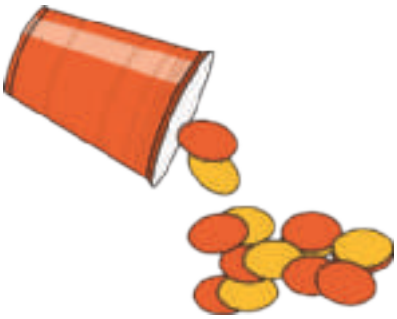

Section Summary

Section Summary
In this section, we noticed shapes in the world around us.

We described and compared shapes.

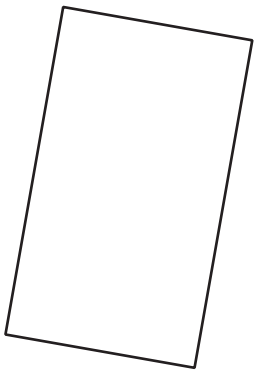

This shape looks like a door that is crooked. It has 4 corners.

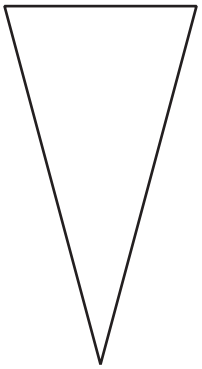

This shape has 2 long sides and 1 shorter side.

The shapes are alike because they have straight sides.

The shapes are different because one has 4 sides and one has 3 sides.

We learned the names of these shapes:

circle

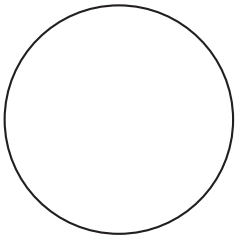

triangle

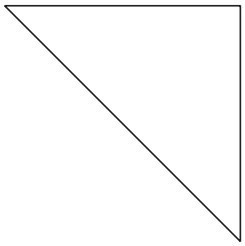

rectangle

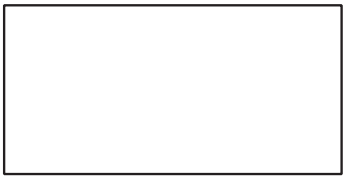

square

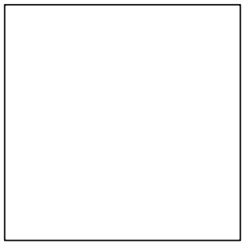

Lesson 10: Put Together Pattern Blocks

- Let’s put together pattern blocks.

Warm-up: Notice and Wonder: Quilts

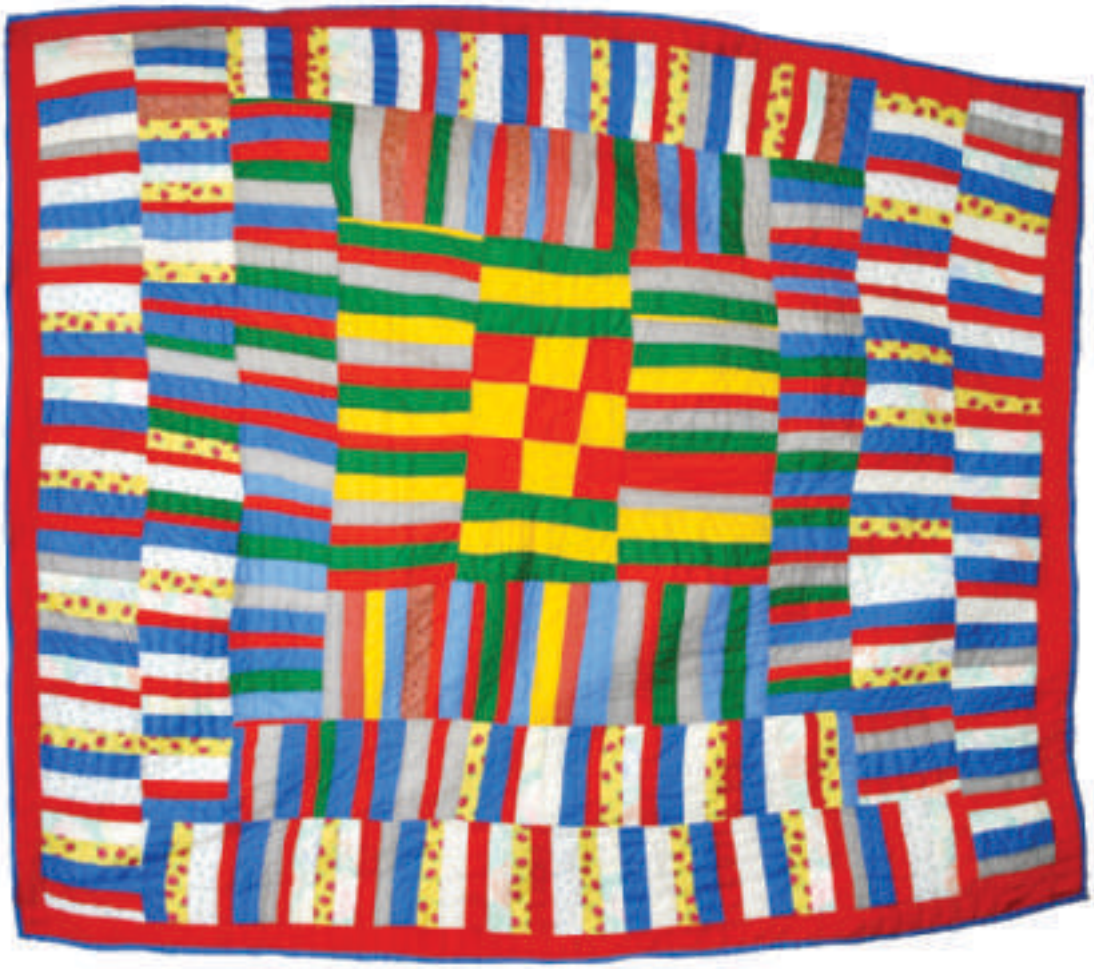

What do you notice?
What do you wonder?

Synthesis:

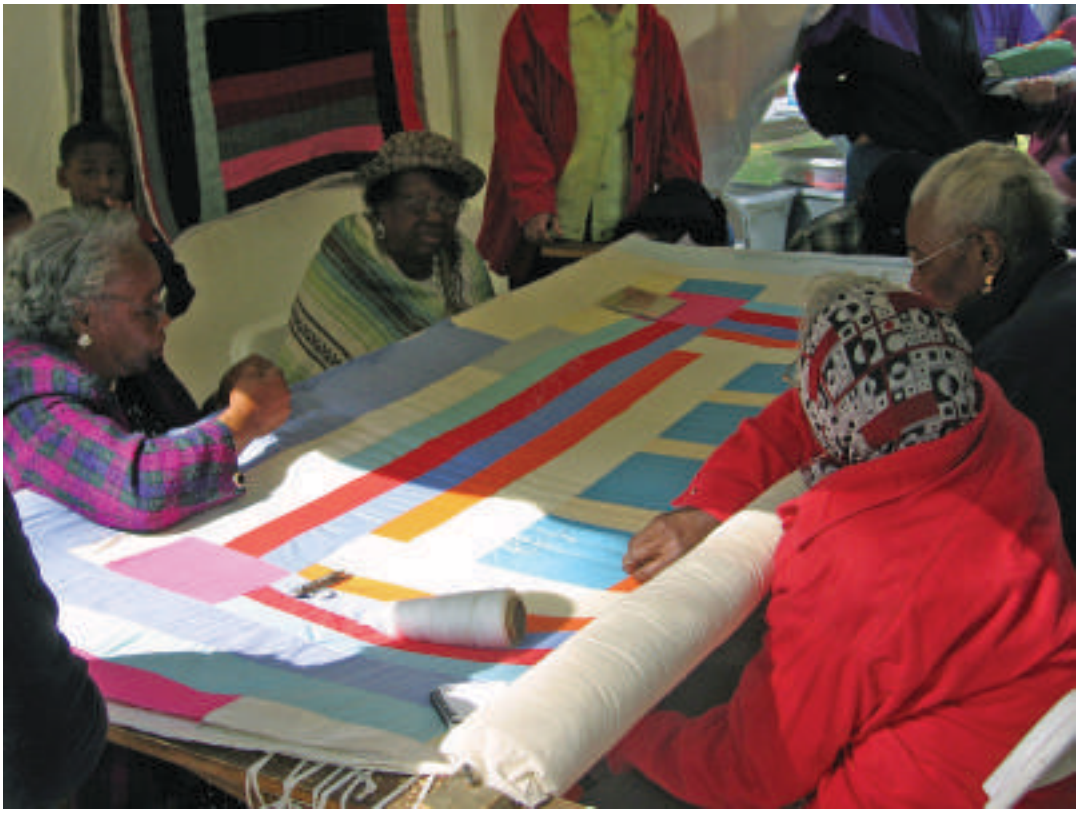

10.1: Introduce Pattern Blocks, Count Out and Build

3 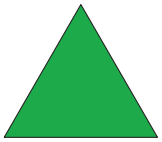 green triangles

6 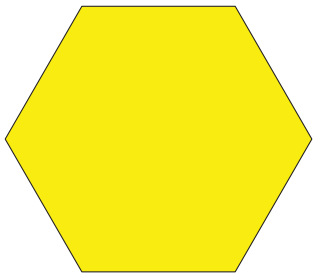 yellow hexagons

8 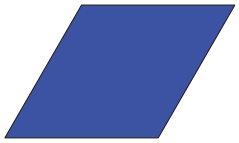 blue rhombuses

4 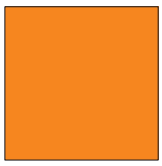 orange squares

I used more _____ than _____.

5 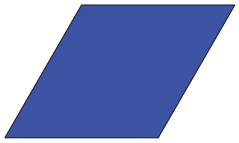 blue rhombuses

2 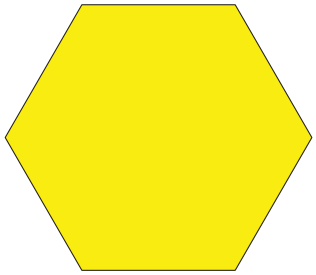 yellow hexagons

4 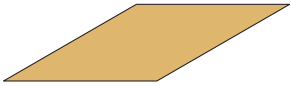 tan rhombuses

7 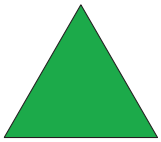 green triangles

I used more _____ than _____.

10.2: Pattern Block Puzzles

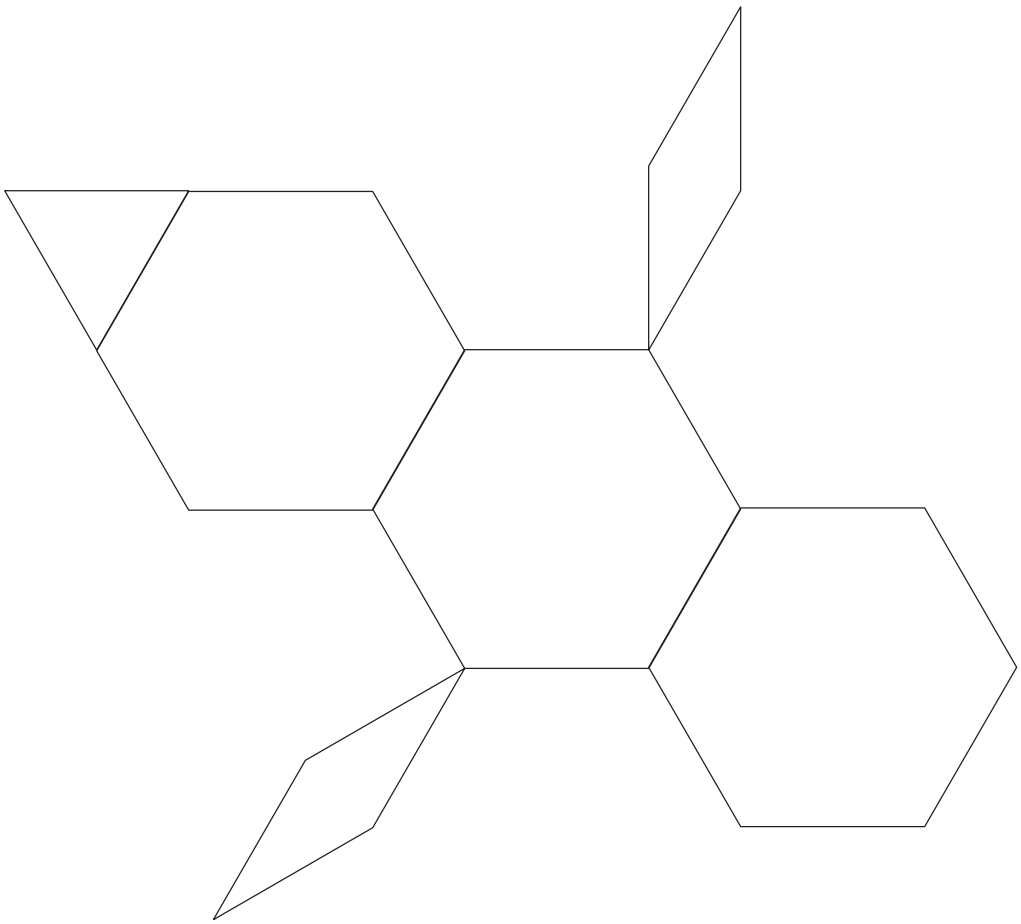

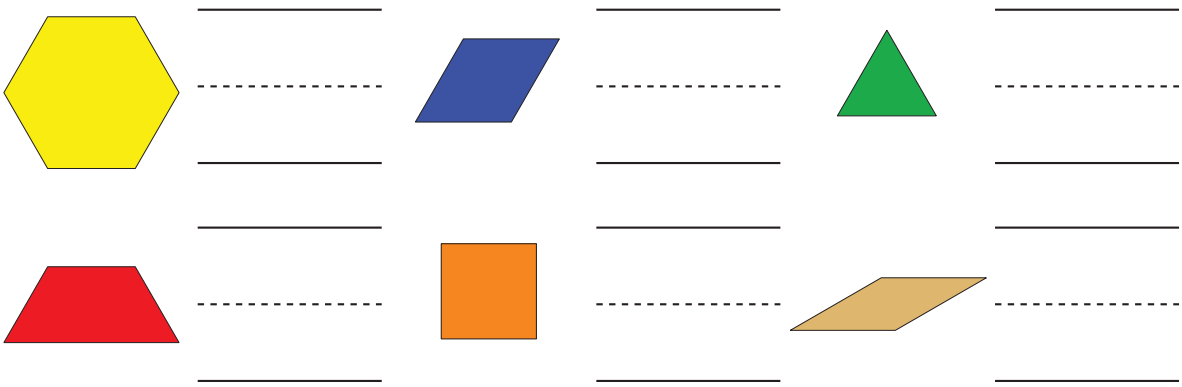

10.3: Centers: Choice Time

Choose a center.

Geoblocks

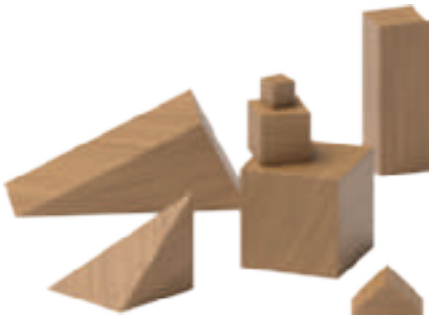

Build Shapes

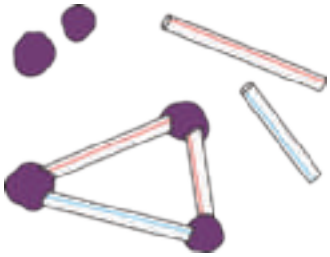

Pattern Blocks

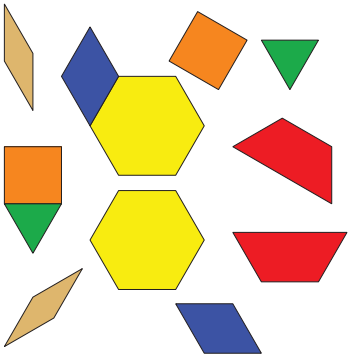

Less, Same, More

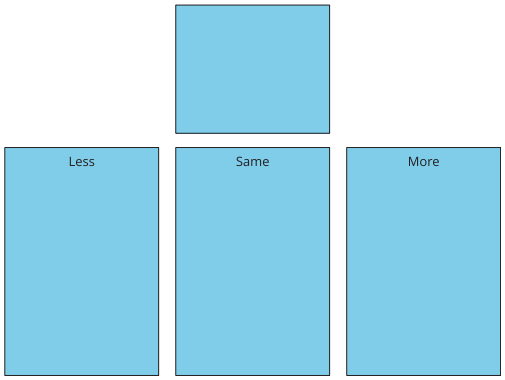

Lesson 11: Same Shapes

- Let’s figure out which shapes are the same.

Warm-up: How Many Do You See: 1 More and 1 Less on 5-frames

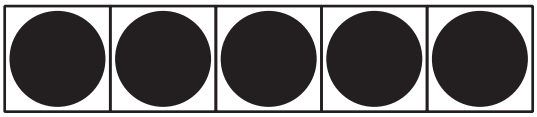

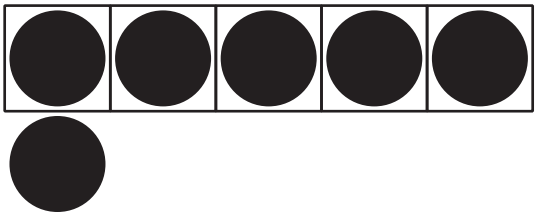

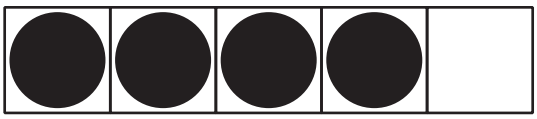

How many do you see?

How do you see them?

11.1:

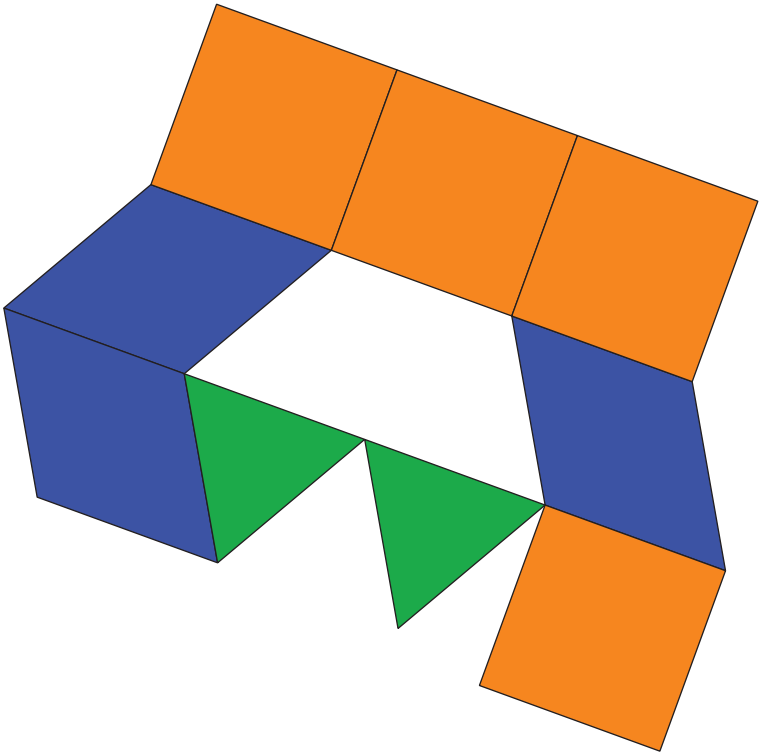

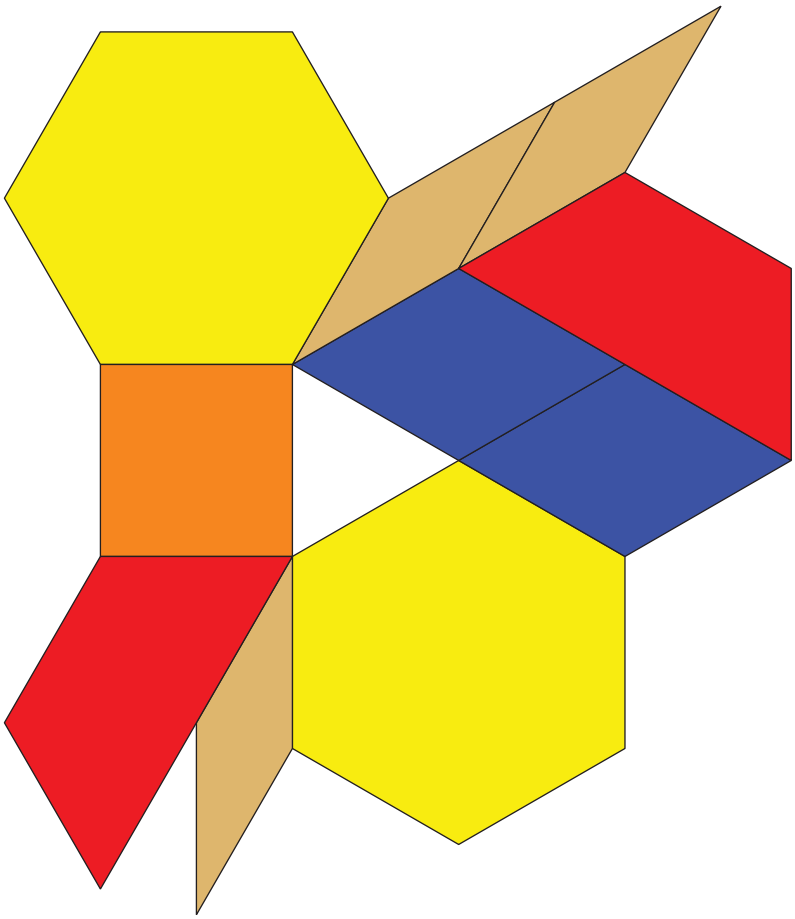

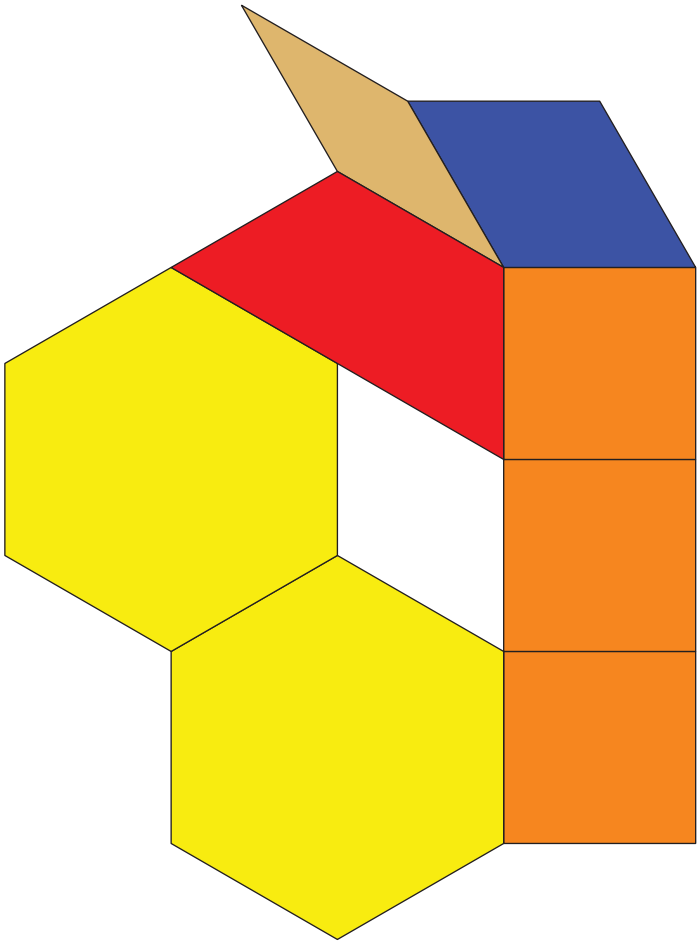

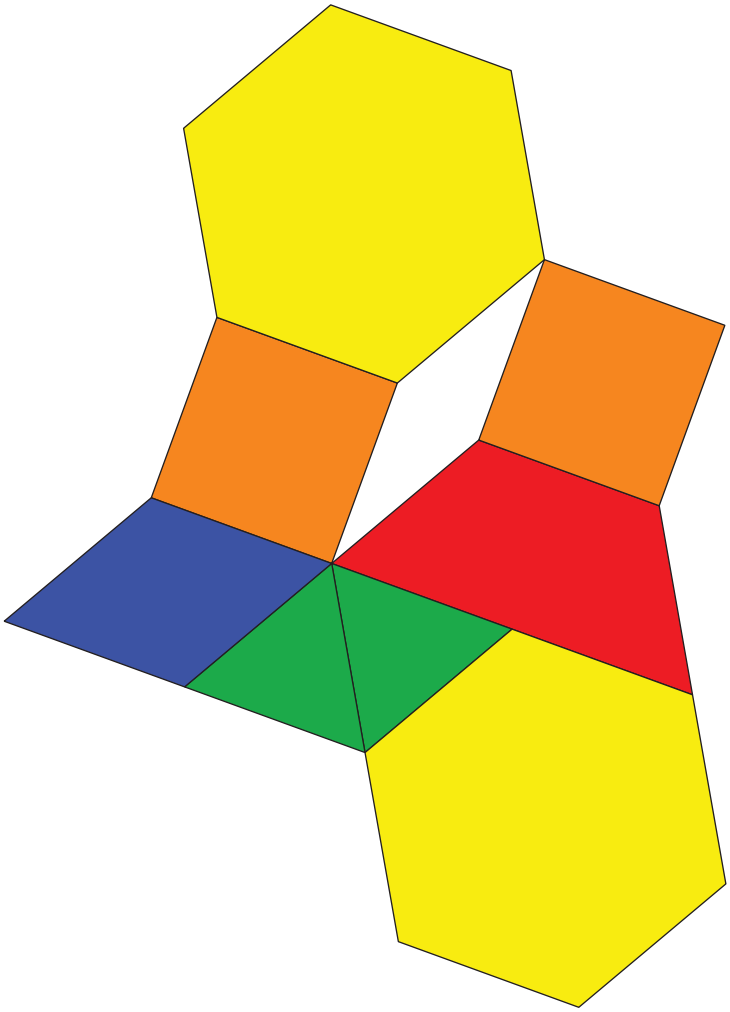

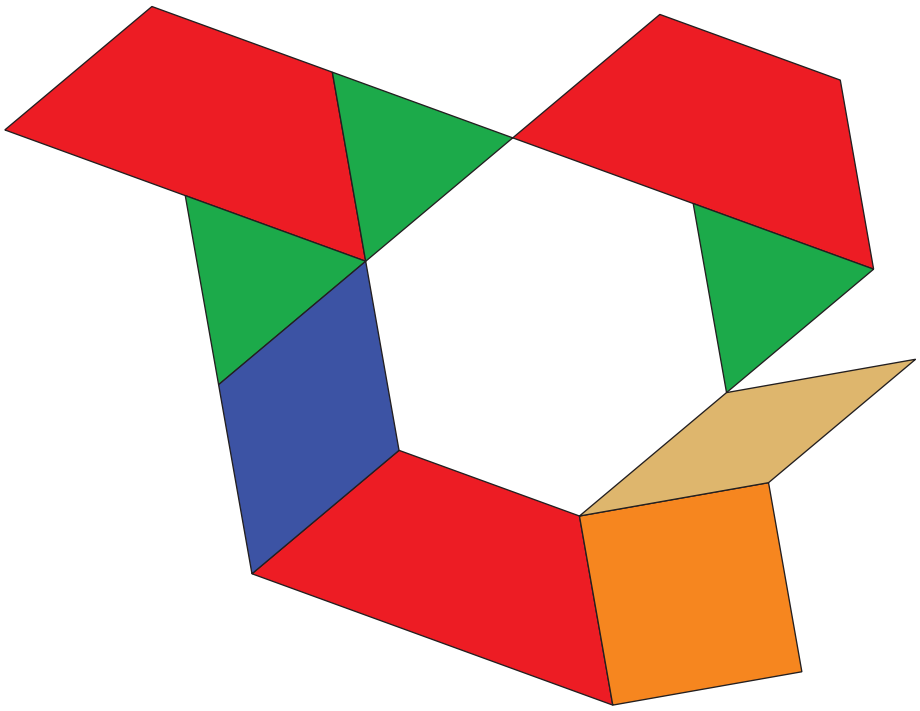

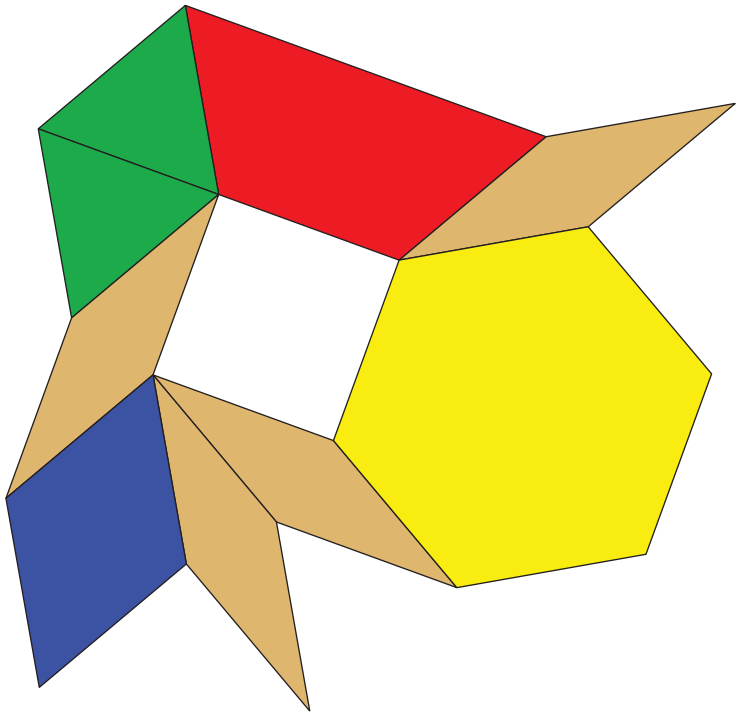

Missing Shapes

11.2:

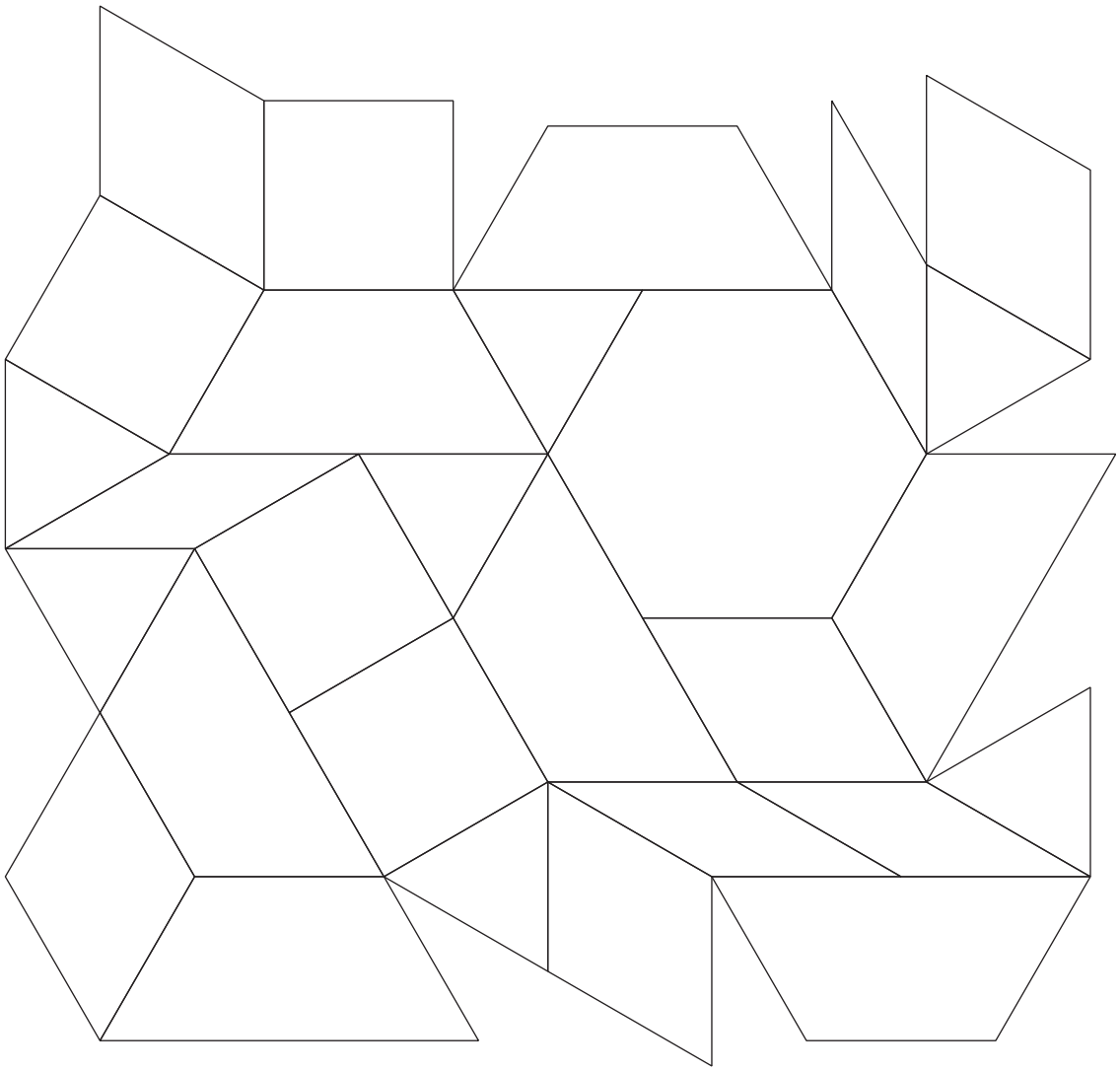

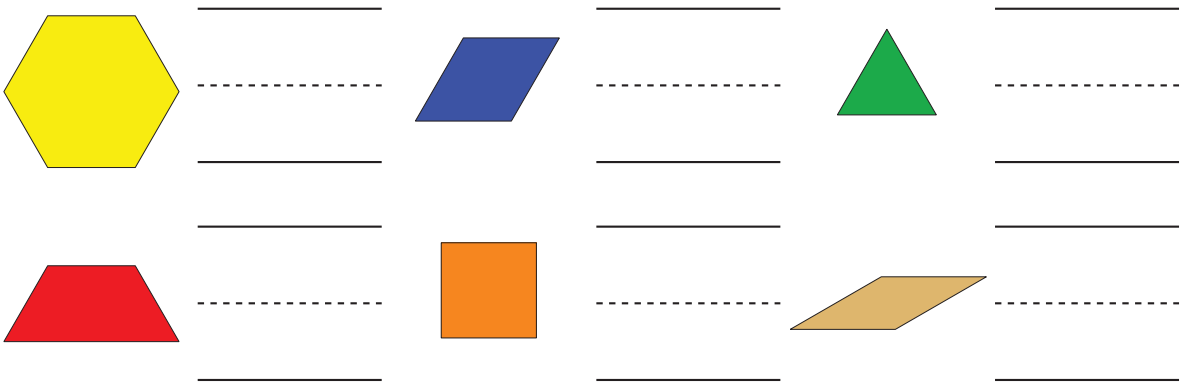

Find the Shape

11.3: Centers: Choice Time

Choose a center.

Geoblocks

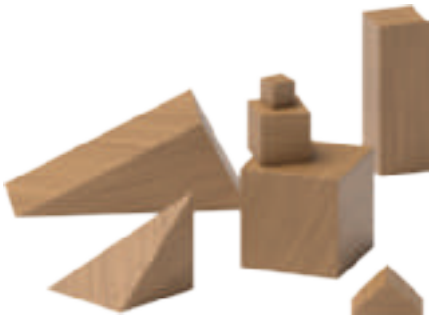

Build Shapes

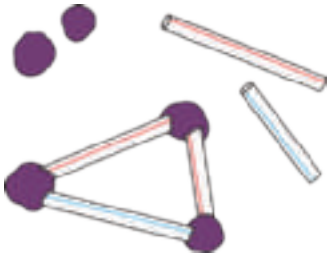

Pattern Blocks

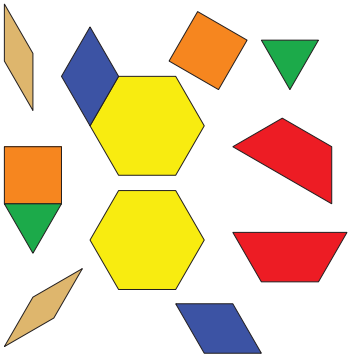

Less, Same, More

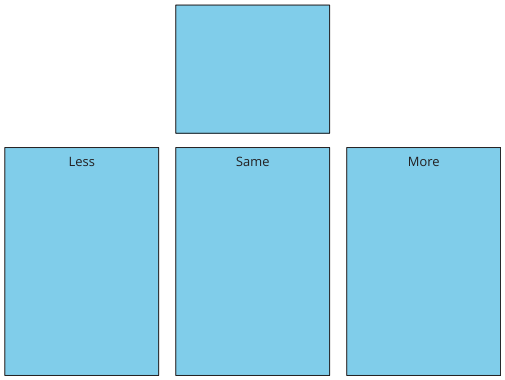

Lesson 12: More than One Way to Make a Shape

- Let’s figure out how many different ways we can make a shape.

Warm-up: Which One Doesn’t Belong: Pattern Block Trapezoids

Which one doesn’t belong?

A

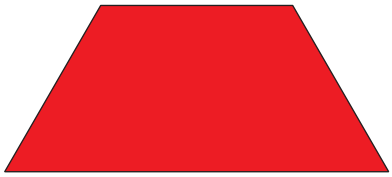

B

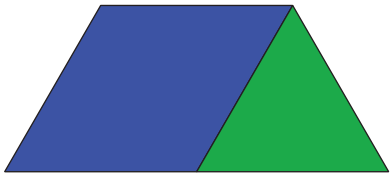

C

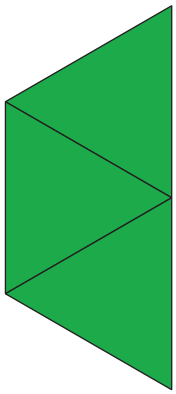

D

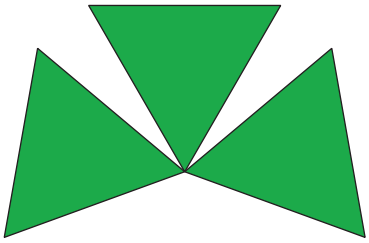

12.1:

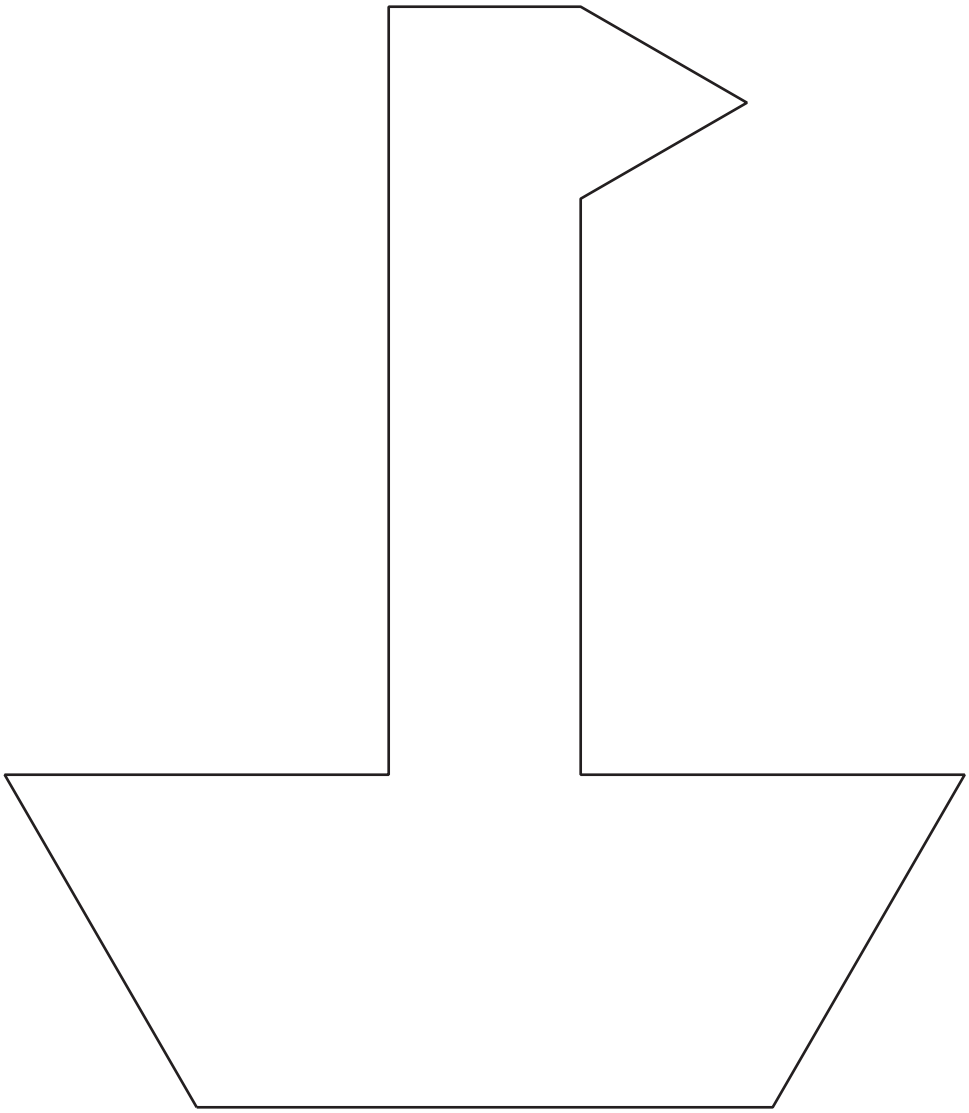

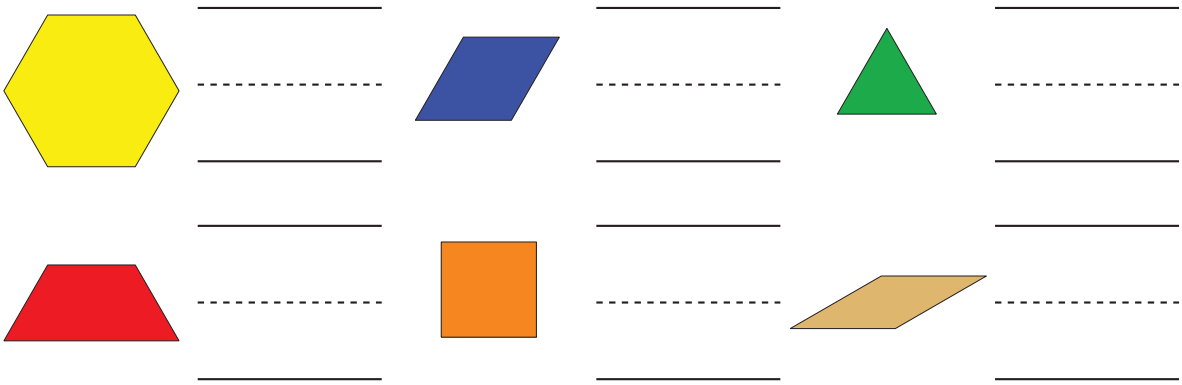

Introduce Pattern Blocks, Puzzle Challenge

12.2:

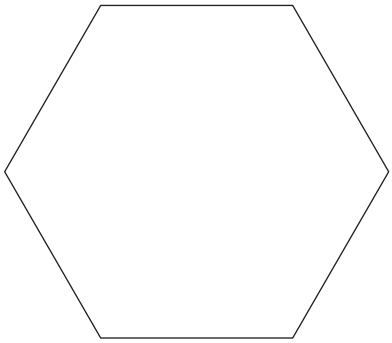

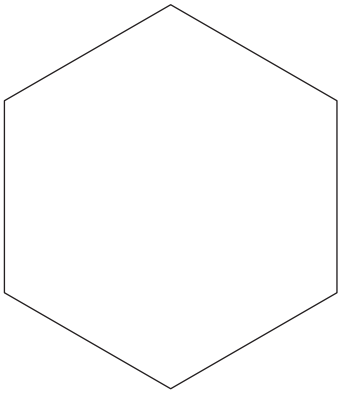

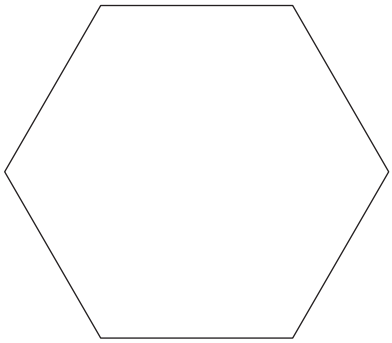

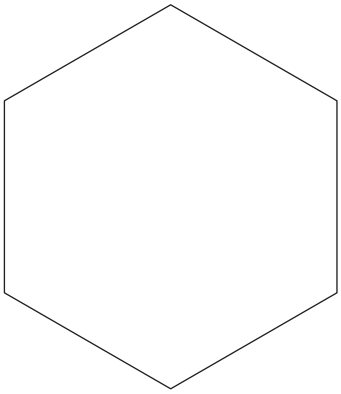

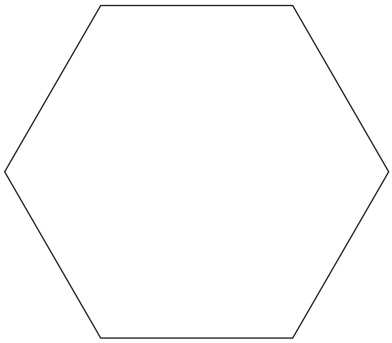

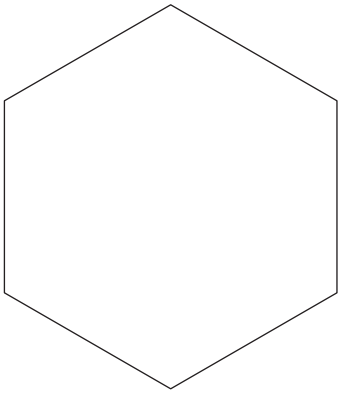

Many Ways to Make a Hexagon

12.3: Centers: Choice Time

Choose a center.

Geoblocks

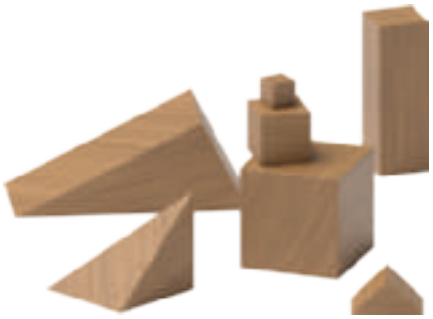

Build Shapes

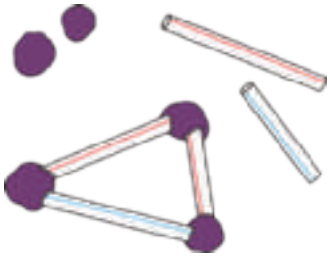

Pattern Blocks

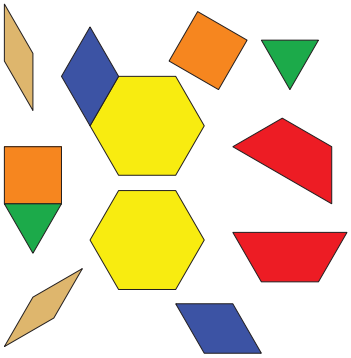

Less, Same, More

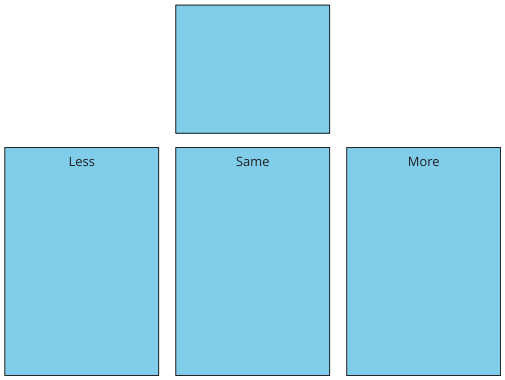

Lesson 13: Describe and Match Shapes

- Let’s build shapes that match.

Warm-up: How Many Do You See: Add On and Rearrange

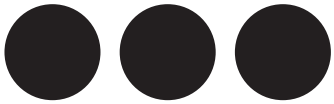

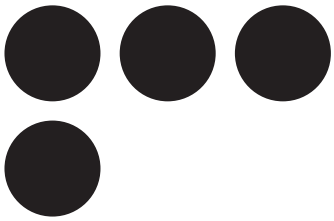

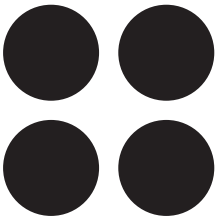

How many do you see?
How do you see them?

13.1:

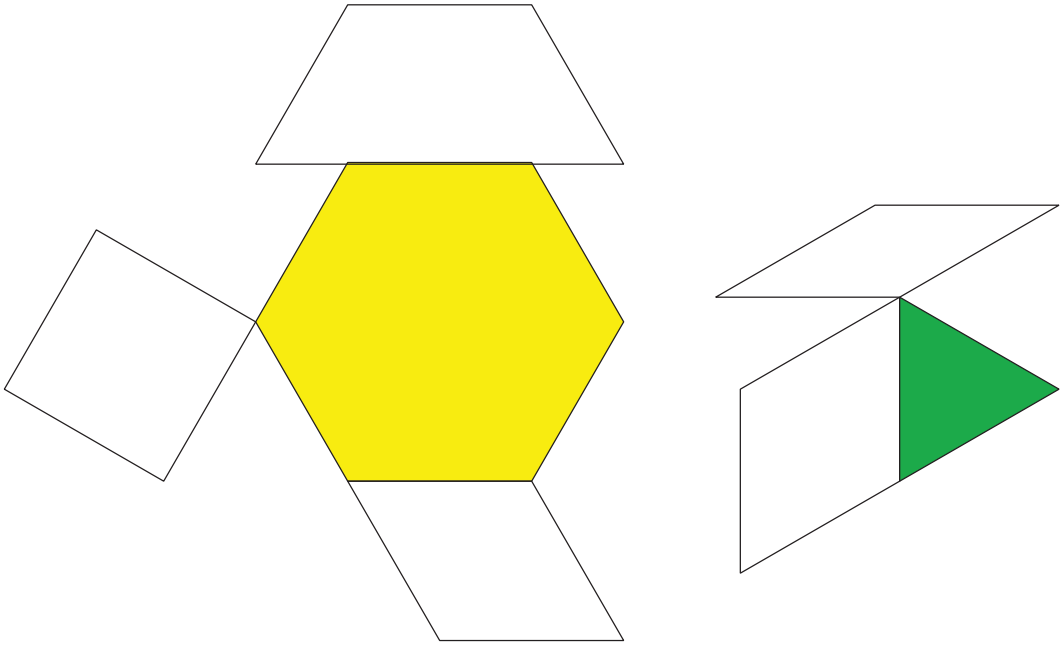

Where are the Pattern Blocks?

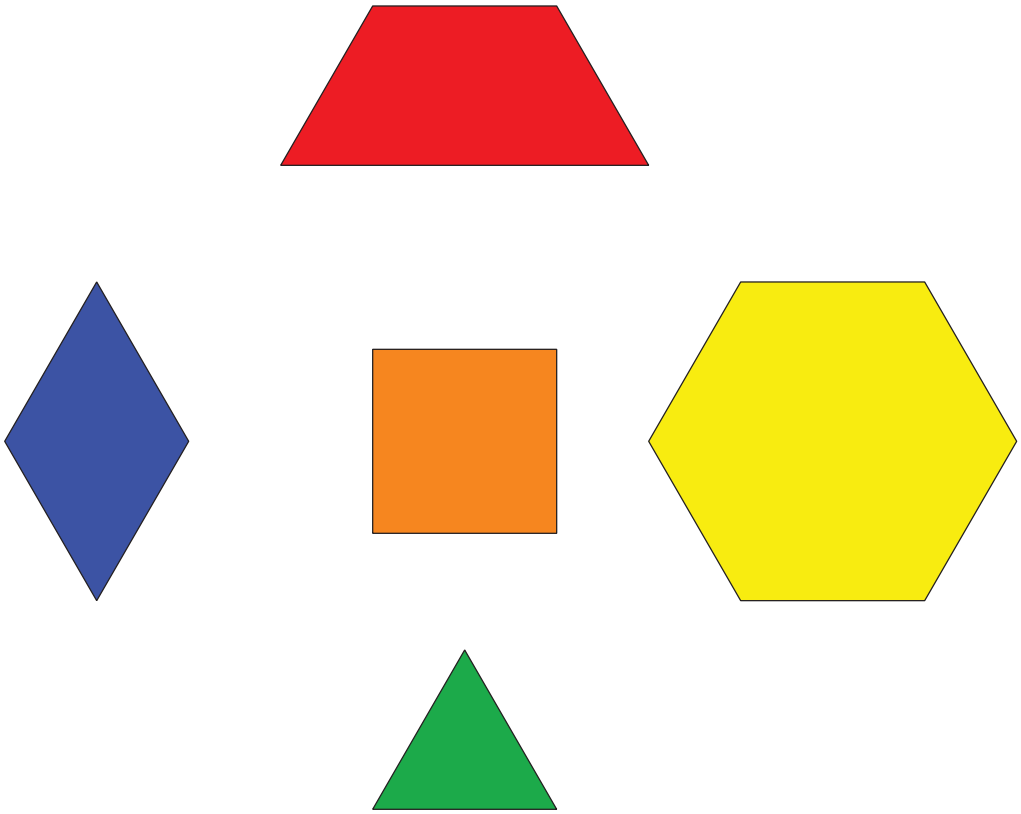

Synthesis:

13.3: Centers: Choice Time

Choose a center.

Match Mine

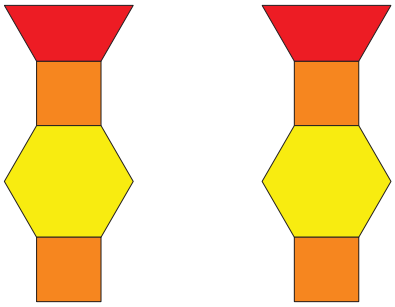

Geoblocks

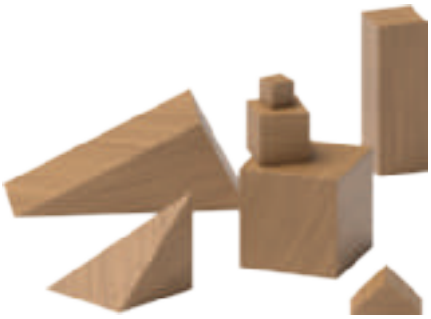

Build Shapes

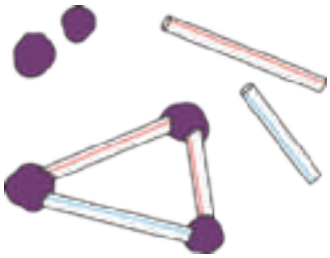

Pattern Blocks

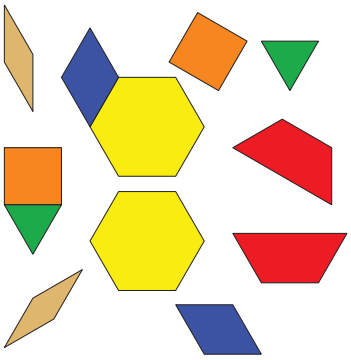

Less, Same, More

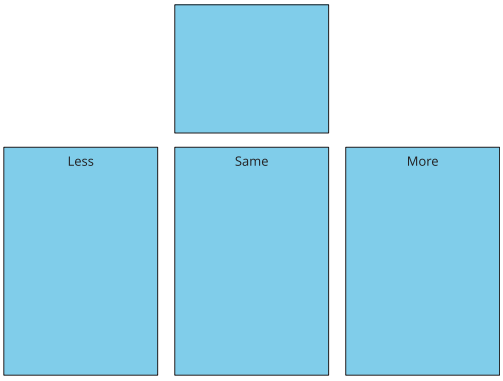

Lesson 14: Shapes in Art

- Let’s find shapes in art and use shapes to make our own art.

Warm-up: Notice and Wonder: Shapes in Art

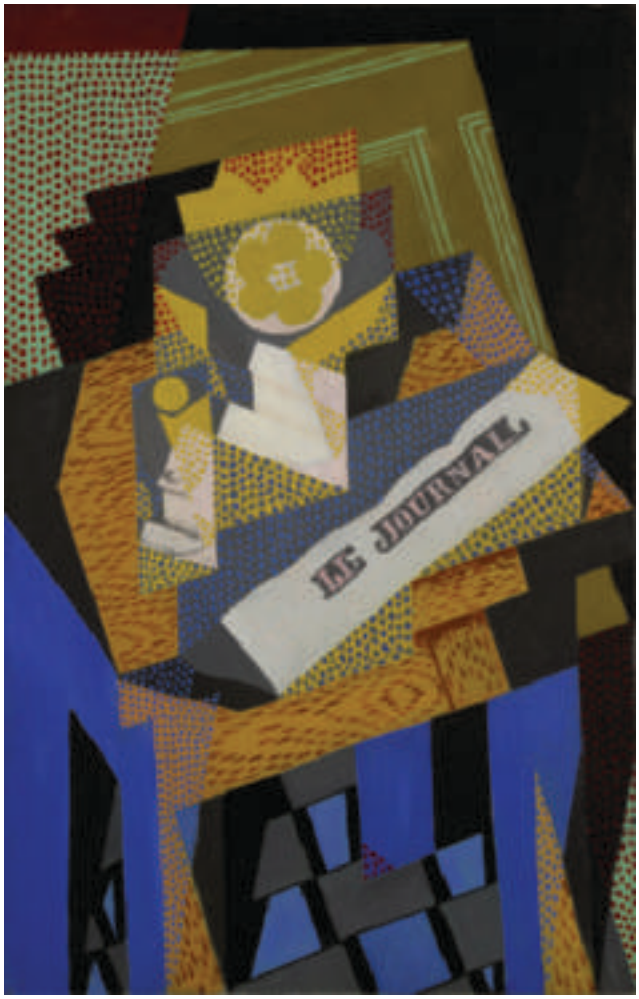

What do you notice?
What do you wonder?

14.3: Centers: Choice Time

Choose a center.

Match Mine

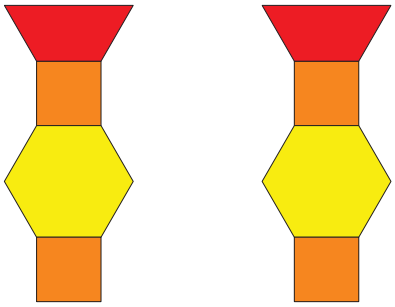

Geoblocks

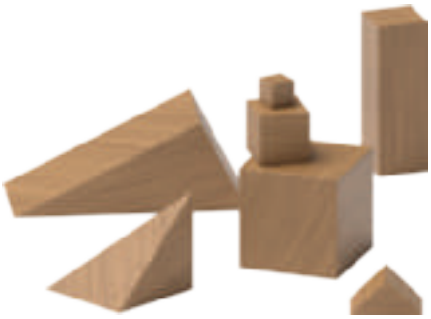

Build Shapes

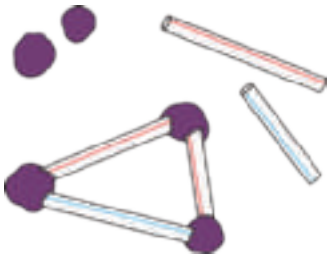

Pattern Blocks

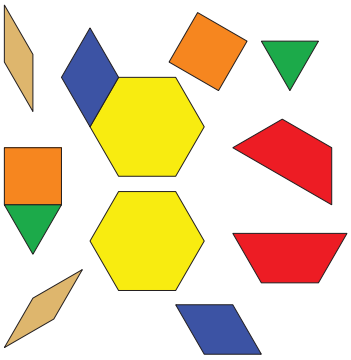

Less, Same, More

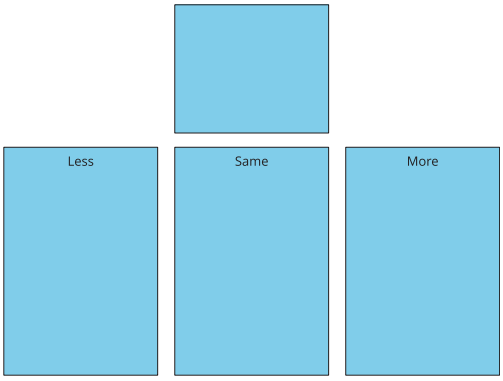

Section Summary

Section Summary

In this section we put shapes together to make larger shapes.

Sometimes we used shapes to make other shapes.

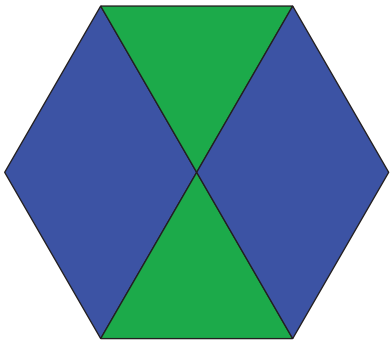

Sometimes we used shapes to make things in the world.

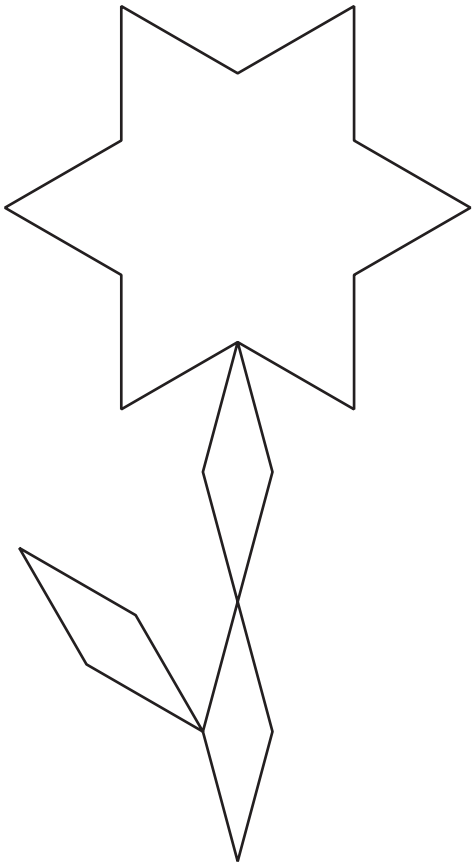

We learned that the same shape can look different when it is moved around.

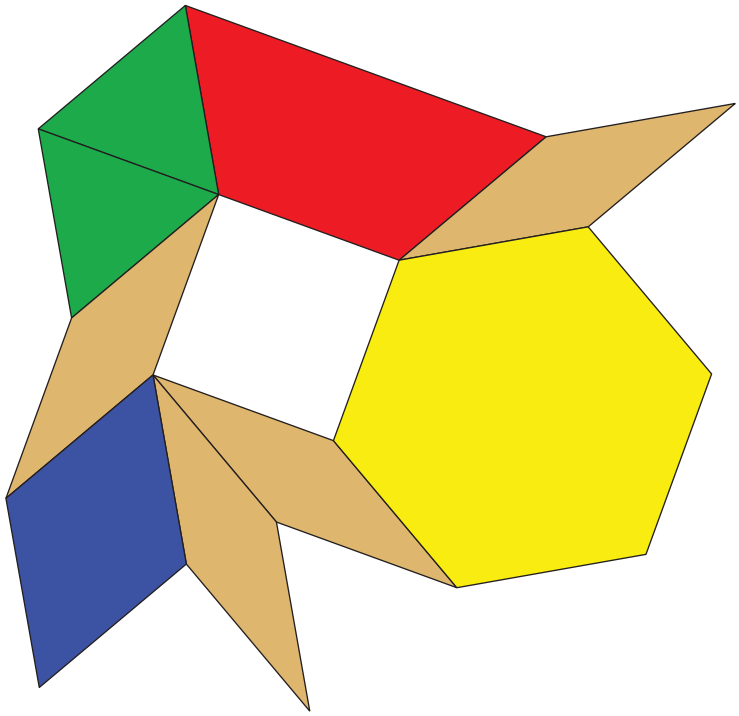

The shape that is missing is the square but it looks different because it is turned.

We also used words like above, below, beside, and next to to describe where shapes are.

Lesson 15: Animal Shape Stamp Art

- Let’s make animals out of shapes.

Warm-up: Notice and Wonder: Animals at the Watering Hole

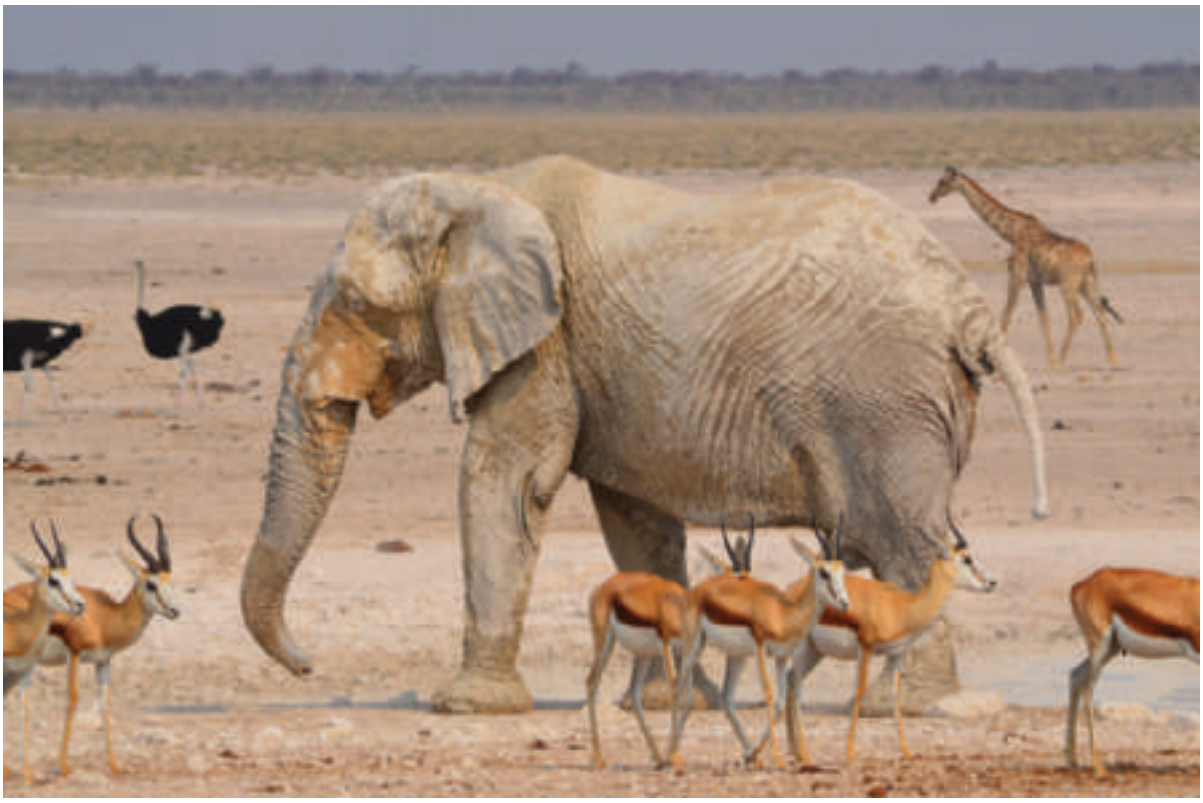

What do you notice?
What do you wonder?

15.1: Animal Print Making

Use the shape stamps to create an animal.

Section A: Practice Problems

1.

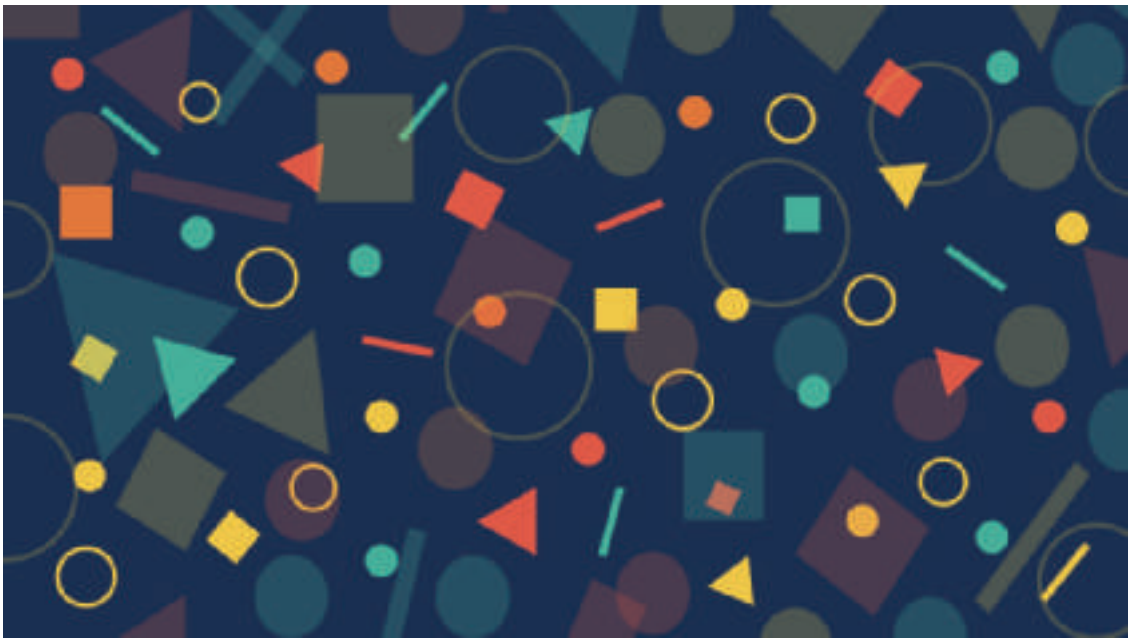

Describe some of the shapes you see in the picture.

(From Unit 3, Lesson 1.)

2. a.

Circle the shape that is the same as 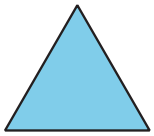

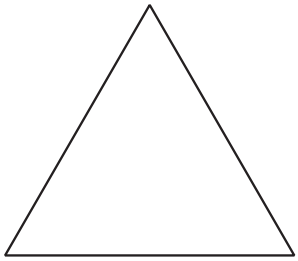

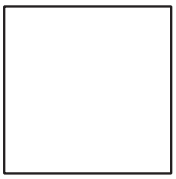

b.

Circle the shape that is the same as 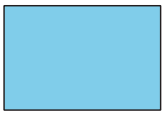

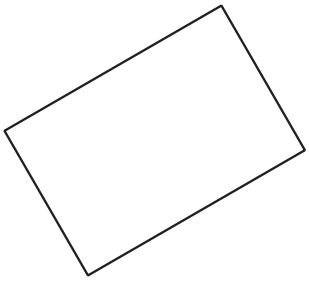

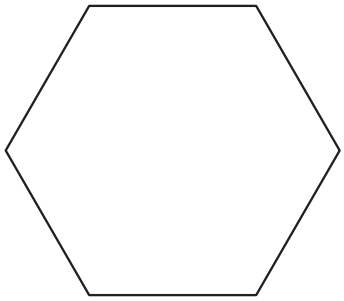

(From Unit 3, Lesson 2.)

3. How are the shapes alike?
   How are they different?

a.

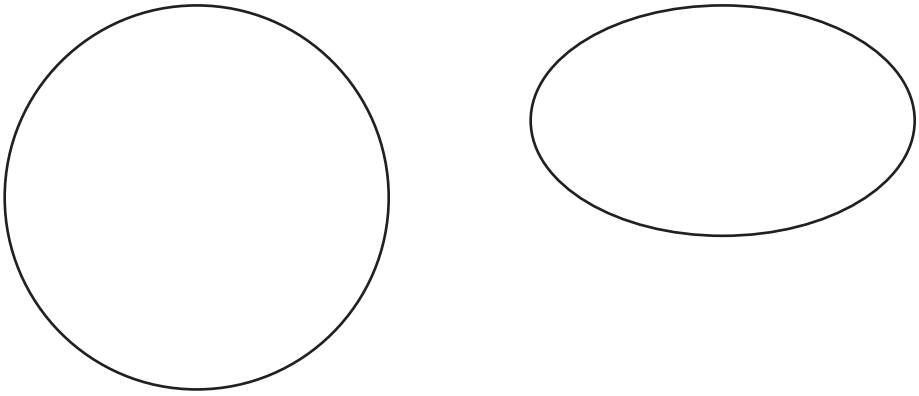

b.

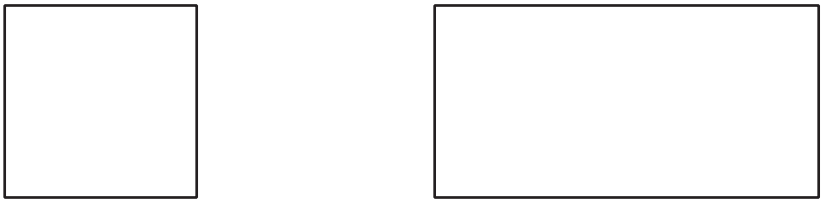

(From Unit 3, Lesson 3.)

4.

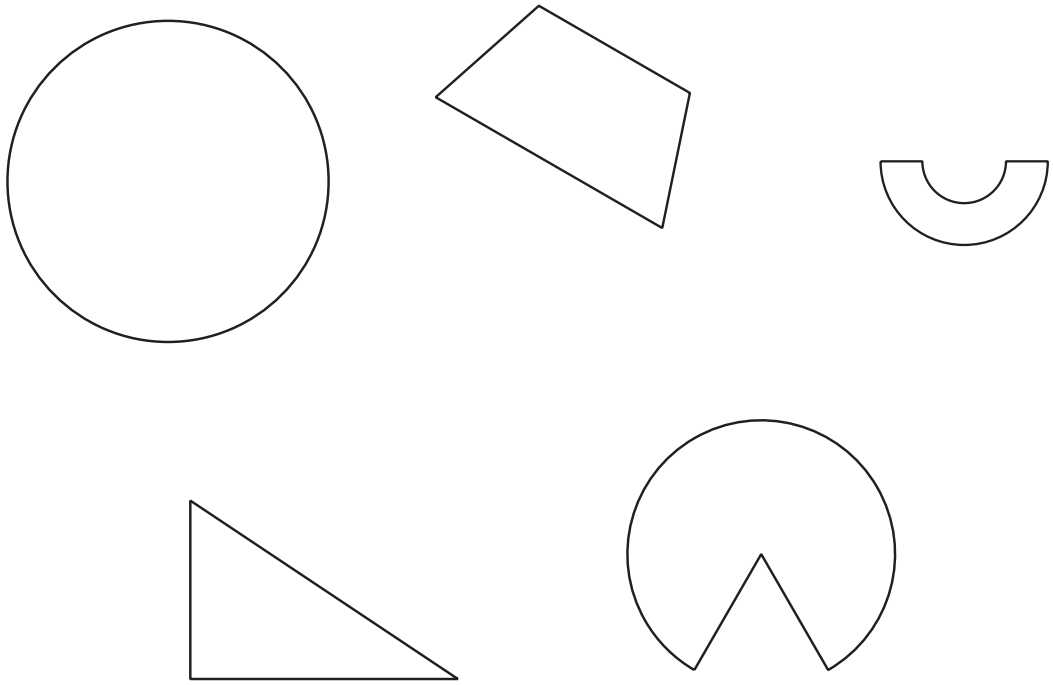

Circle the shapes that have curved sides.

(From Unit 3, Lesson 4.)

5.

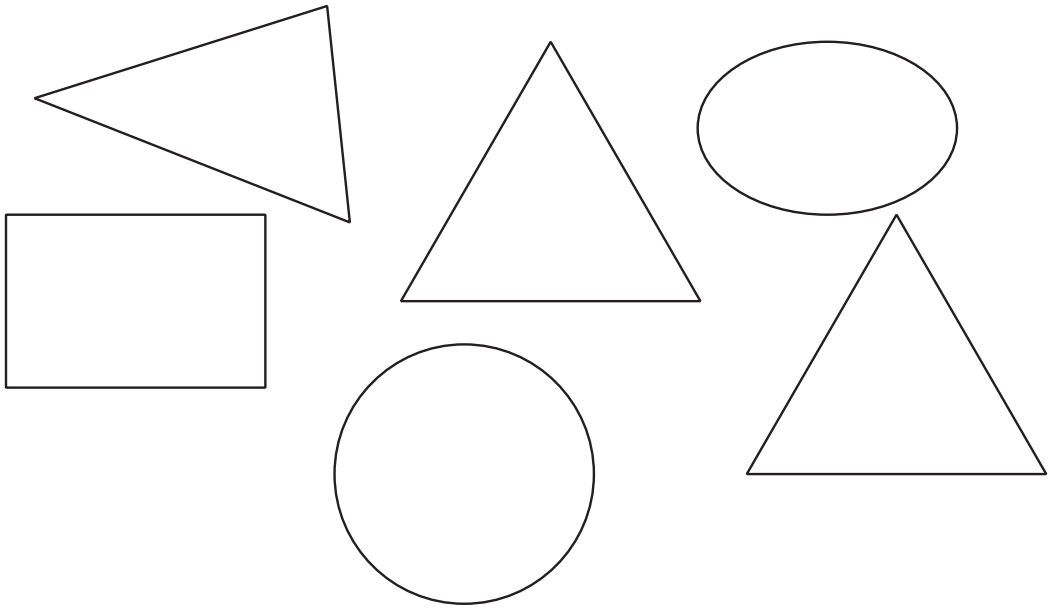

Color in the triangles.
   Cross out the shapes that are not triangles.

(From Unit 3, Lesson 5.)

6.

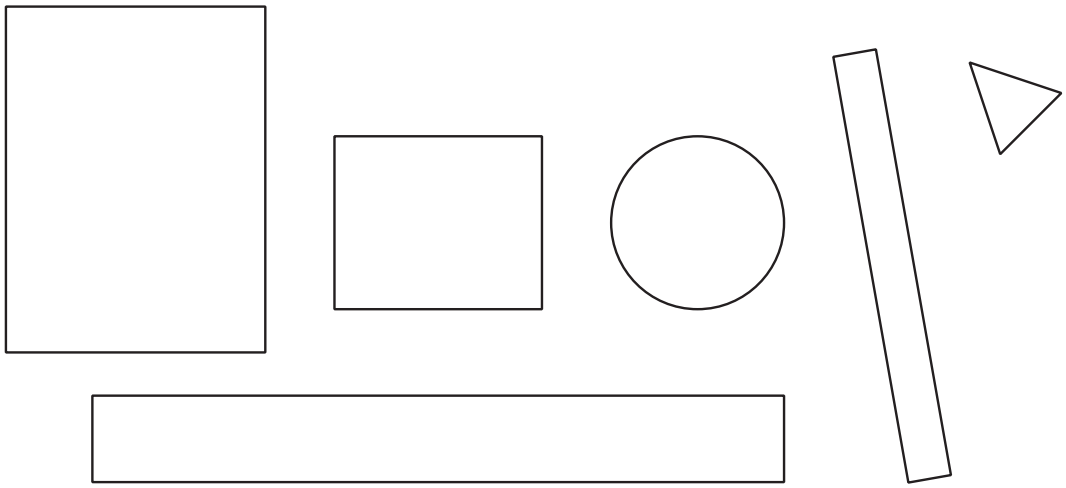

Color in the rectangles.
   Cross out the shapes that are not rectangles.

(From Unit 3, Lesson 6.)

7. Circle the rectangle that is longer.

a.

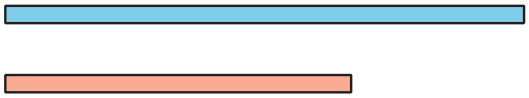

b.

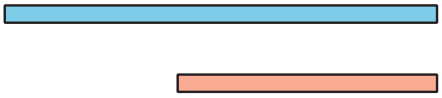

c.

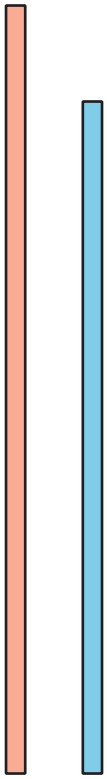

d.

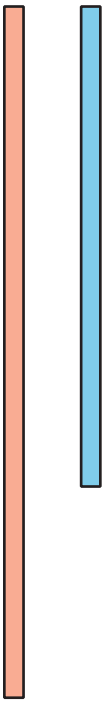

(From Unit 3, Lesson 7.)

8. a.

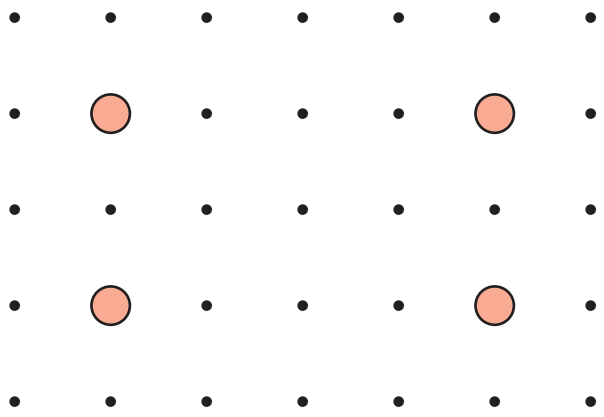

Connect the dots.
What shape did you draw?

b.

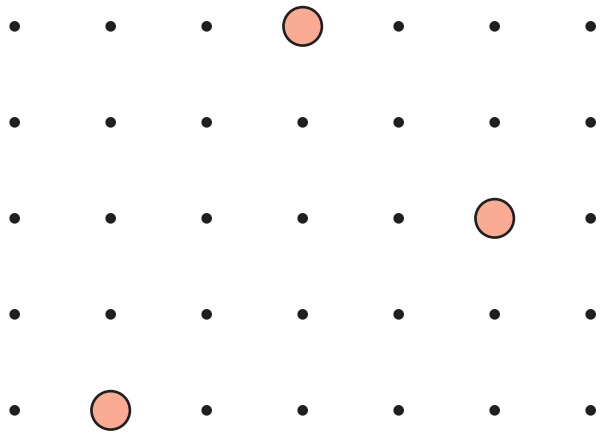

Connect the dots.
What shape did you draw?

c.

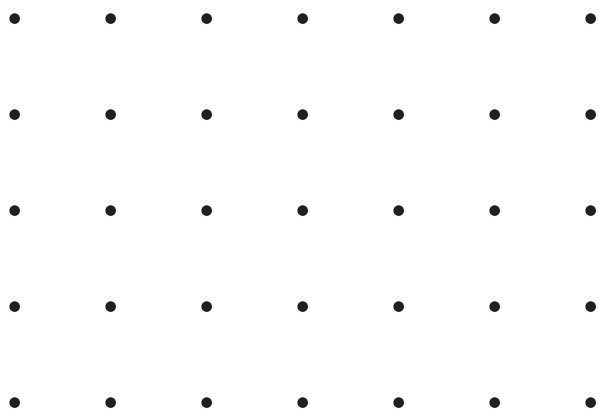

Draw a shape with 4 sides and 4 corners on the dot paper

(From Unit 3, Lesson 8.)

9.

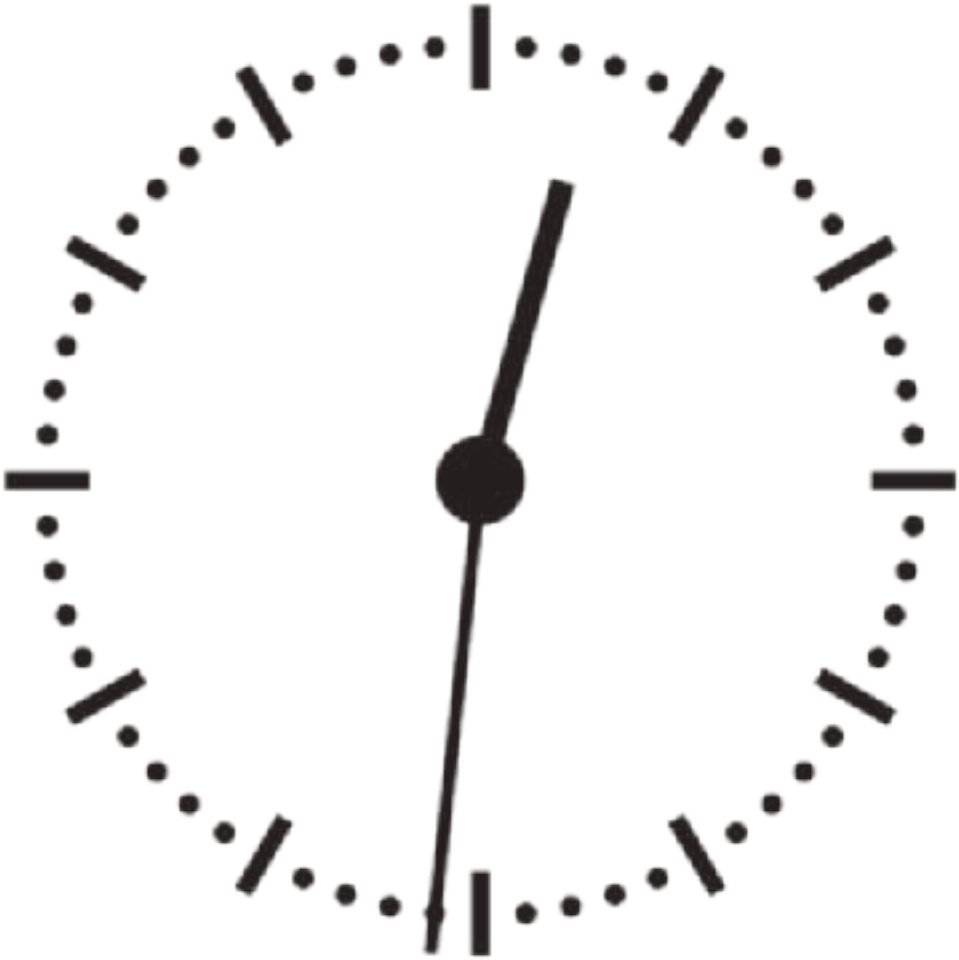

What shapes do you see in this picture?

(From Unit 3, Lesson 9.)

10. **Exploration**

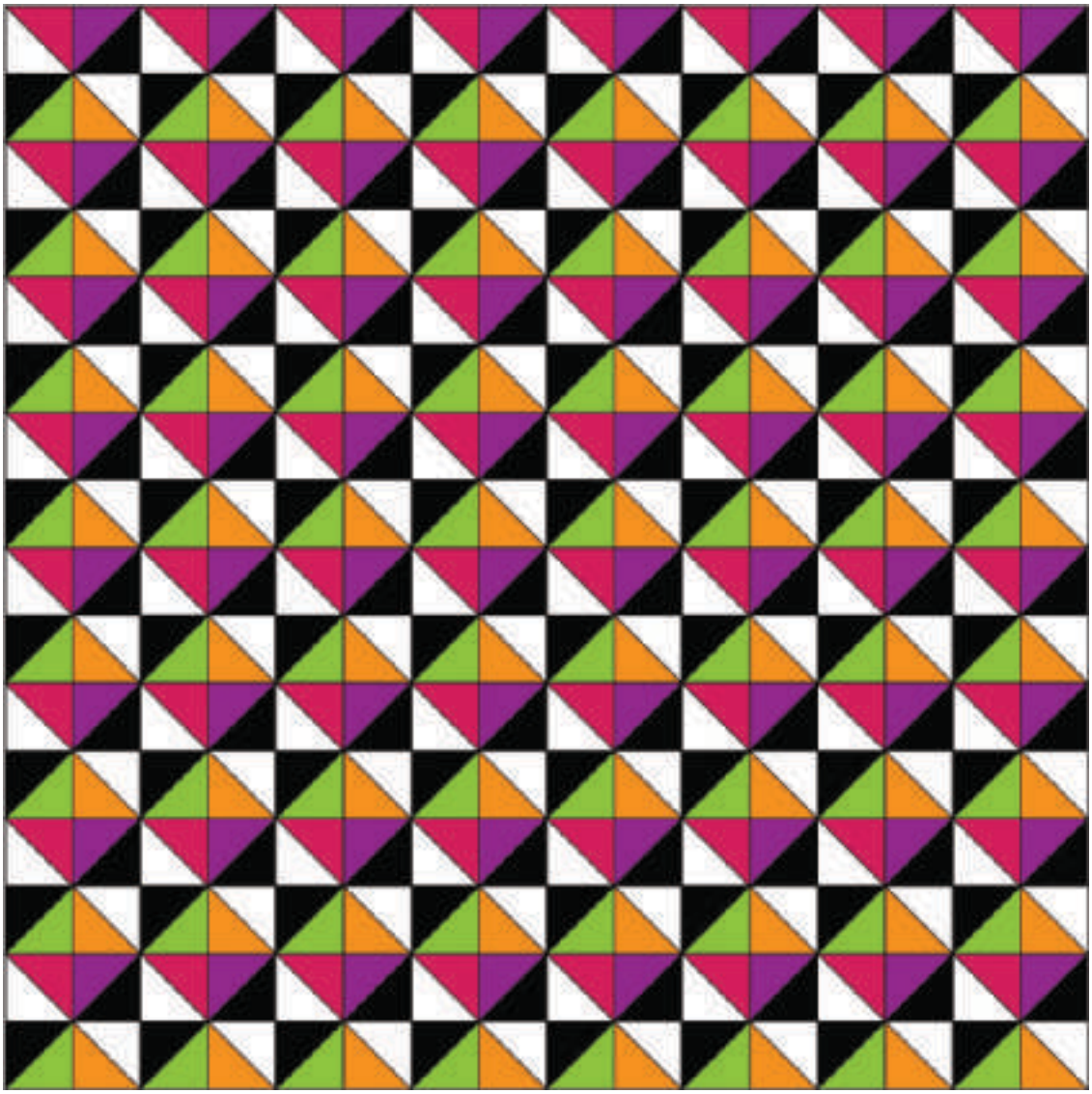

a. Where do you see triangles in this picture?

b. Where do you see rectangles in this picture?

11. **Exploration**

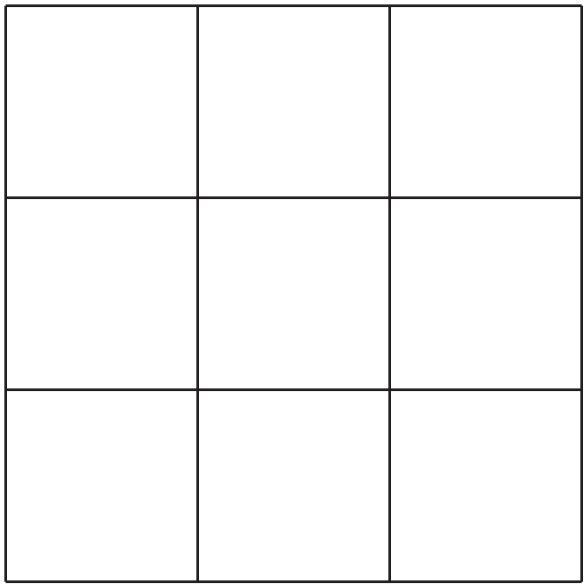

a. How many different size squares do you see?

b. How many squares do you see altogether?

Section B: Practice Problems

1. a.

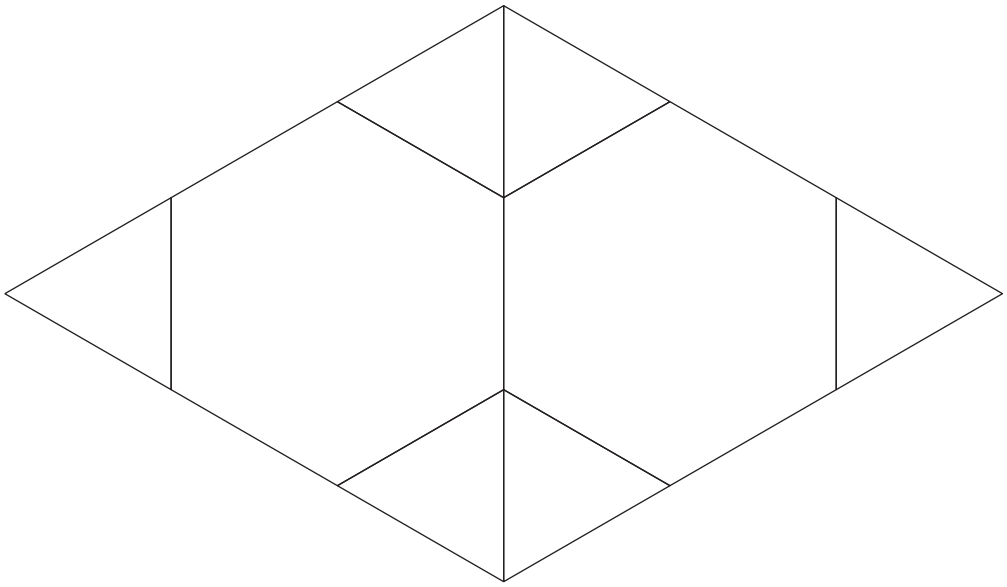

Fill in the pattern block puzzle.

b. How many green triangles did you use? _____

c. How many yellow hexagons did you use? _____

(From Unit 3, Lesson 10.)

2. a.

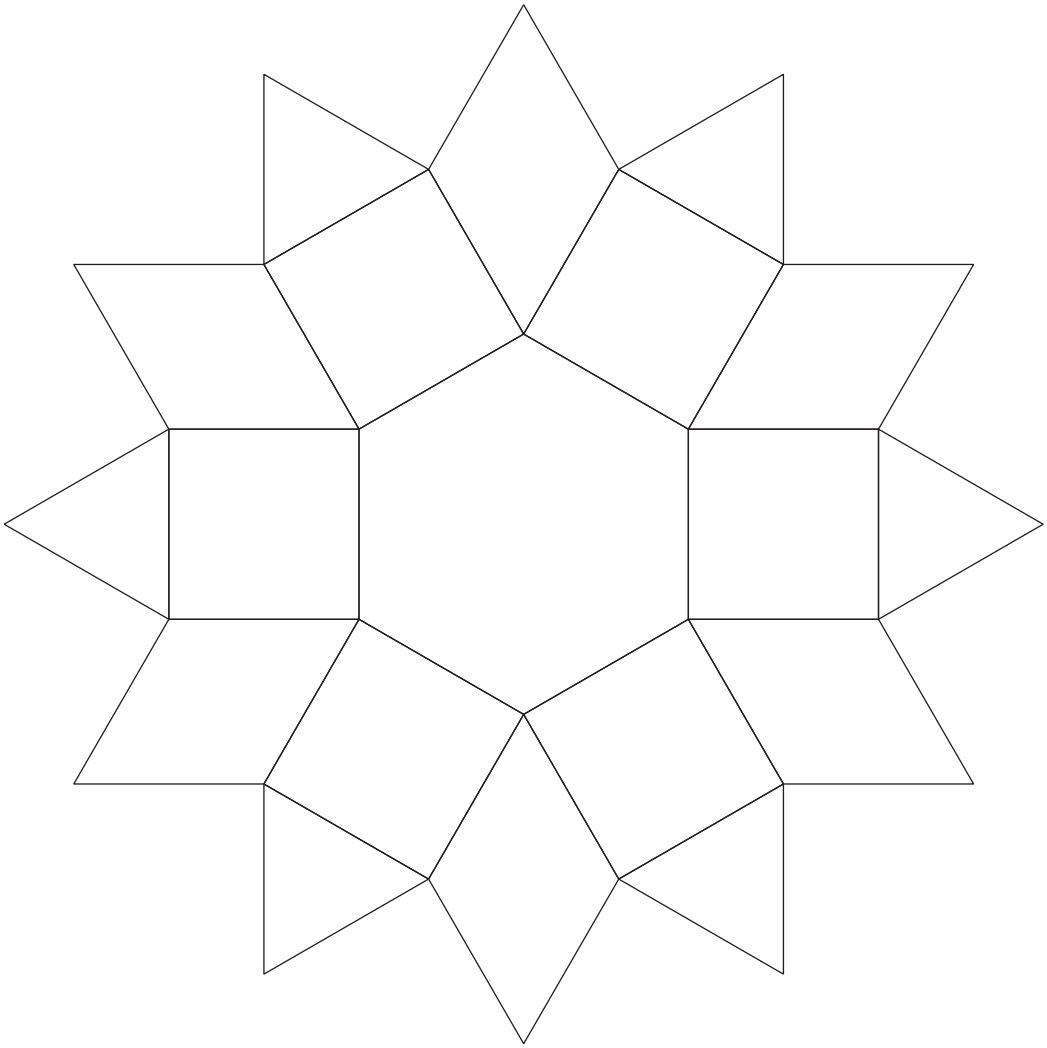

Color in all of the squares.

b. How many squares did you color? _____

_____

(From Unit 3, Lesson 11.)

3.

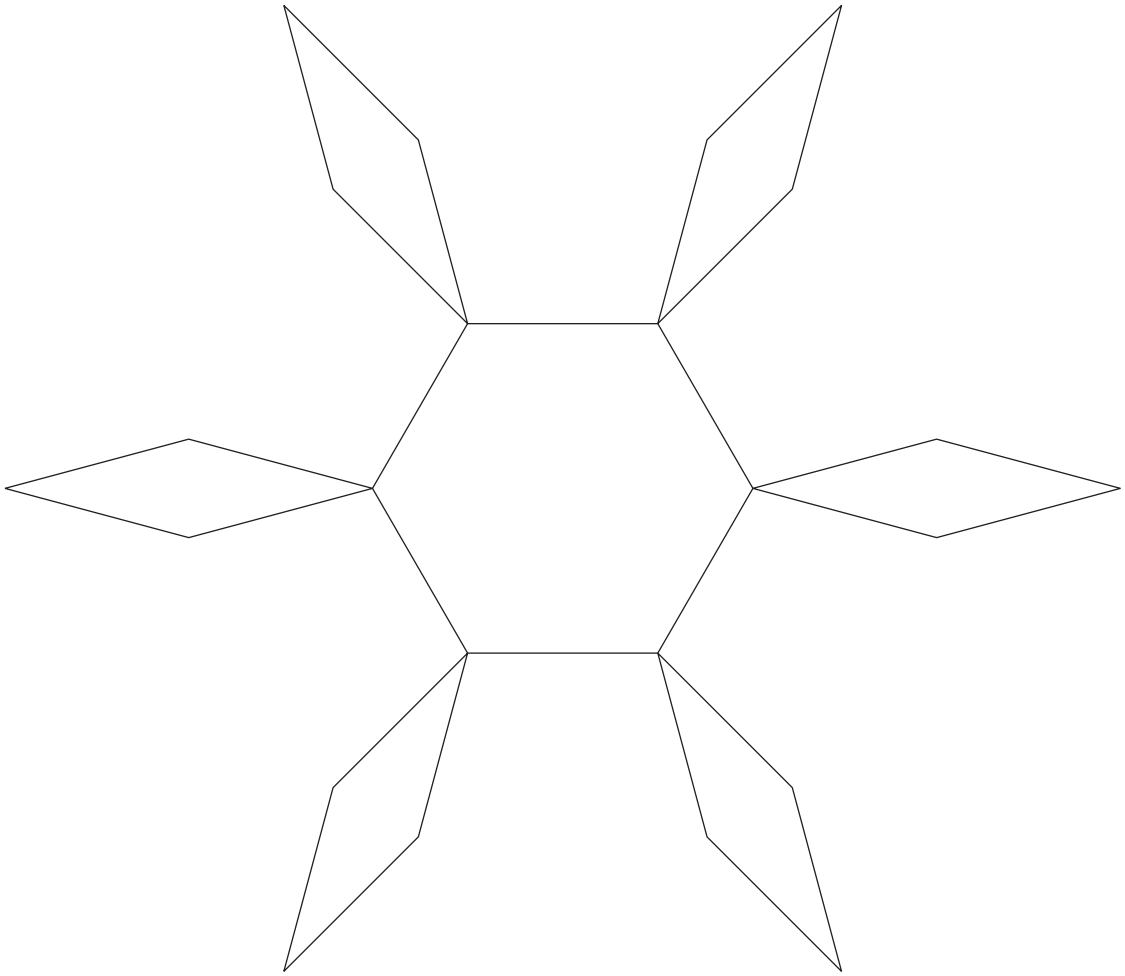

Fill in the puzzle.

Can you fill in the puzzle a different way?

(From Unit 3, Lesson 12.)

4. a. Build a shape with a hexagon, 3 triangles, and a square.

   b. Describe where the square is in the shape.

(From Unit 3, Lesson 13.)

5.

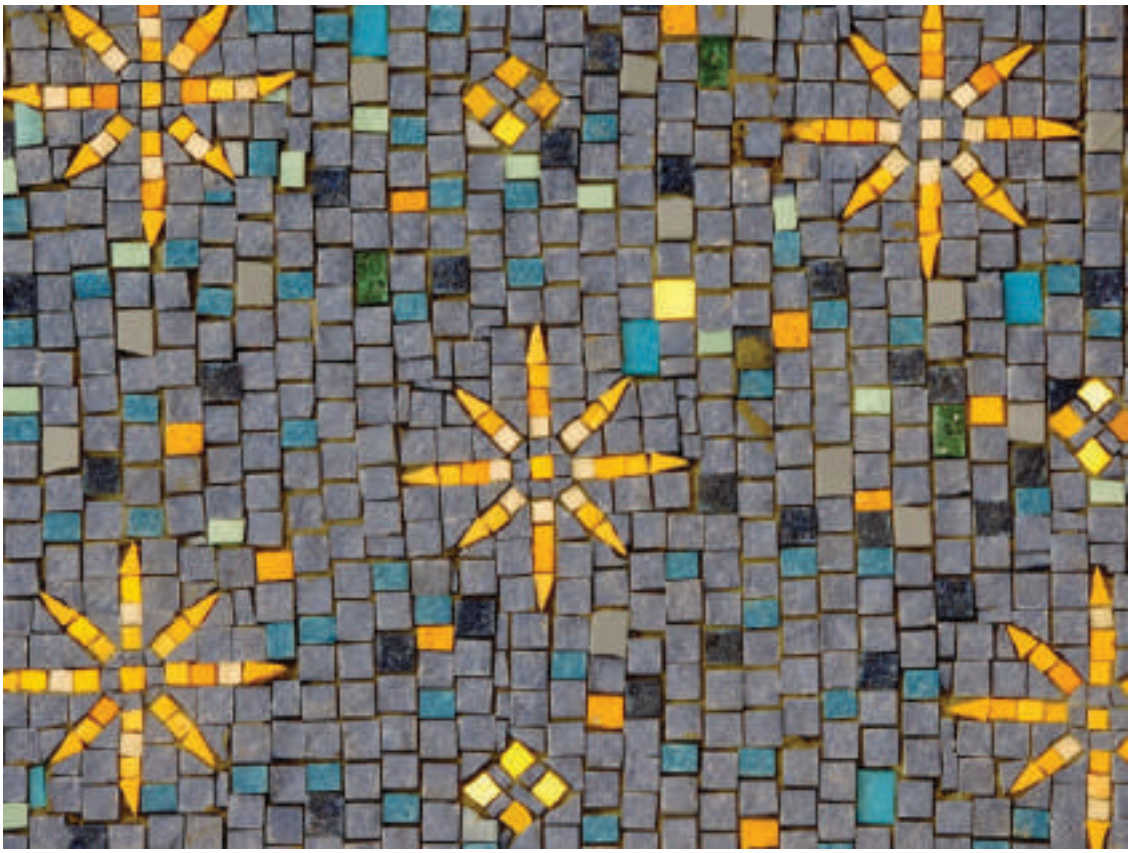

What shapes do you recognize in the picture?

(From Unit 3, Lesson 14.)

6. **Exploration**

How many different ways can you fill in the puzzle?

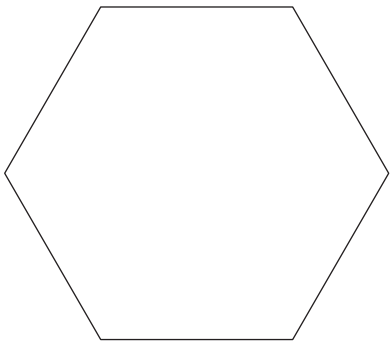

7. **Exploration**

a. Fill in the pattern block puzzle in some different ways.

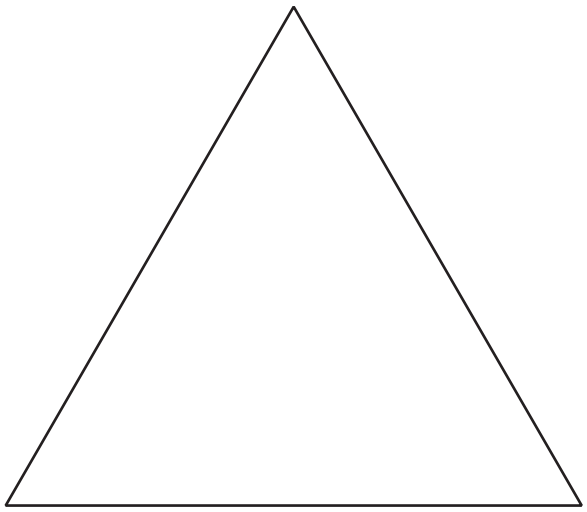

b. Jada filled in the puzzle with 9 pattern blocks. Which pattern blocks do you think Jada used?

c. Can you fill in the puzzle with 3 pattern blocks?

Credits

CKMath K–8 was originally developed by Open Up Resources and authored by Illustrative Mathematics, https://www.illustrativemathematics.org, and is copyrighted as 2017–2019 by Open Up Resources. It is licensed under the Creative Commons Attribution 4.0 International License (CC BY 4.0). The Open Up Resources K–8 Math Curriculum is available at: https://www.openupresources.org/math-curriculum/.

Adaptations and updates to the IM K–8 Math English language learner supports are copyright 2019 by Open Up Resources and licensed under the Creative Commons Attribution 4.0 International License (CC BY 4.0),

Adaptations and updates to IM K–8 Math are copyright 2019 by Illustrative Mathematics, including the additional English assessments marked as "B", and the Spanish translation of assessments marked as "B". These adaptions and updates are licensed under the Creative Commons Attribution 4.0 International License (CC BY 4.0).

This particular work is based on additional work of the Core Knowledge® Foundation (www.coreknowledge.org) made available through licensing under a Creative Commons Attribution-NonCommercial-ShareAlike 4.0 International License.

Illustration and Photo Credits

Panther Media GmbH / Alamy Stock Vector: Cover B

Illustrative Math K–8 / Cover Image, all interior illustrations, diagrams, and pictures / Copyright 2019 / Licensed under the Creative Commons Attribution 4.0 International License (CC BY 4.0).

These materials include public domain images or openly licensed images that are copyrighted by their respective owners, unless otherwise noted/credited. Openly licensed images remain under the terms of their respective licenses.

Core Knowledge®

CKMath™

Core Knowledge MATHEMATICS™

CKMath™

Core Knowledge MATHEMATICS™

A comprehensive program for mathematical skills and concepts
as specified in the ***Core Knowledge Sequence***
(content and skill guidelines for Grades K–8).

Core Knowledge MATHEMATICS™
units at this level include:

Math in Our World
Numbers 1-10
Flat Shapes All Around Us
Understanding Addition and Subtraction
Composing and Decomposing Numbers to 10
Numbers 0–20
Solid Shapes All Around Us
Putting it All Together

www.coreknowledge.org

Core Knowledge Curriculum Series™

ISBN: 979-8-88970-978-7: